BYJU'S EXAM PREP

CMAT 2022 Official Answer Key

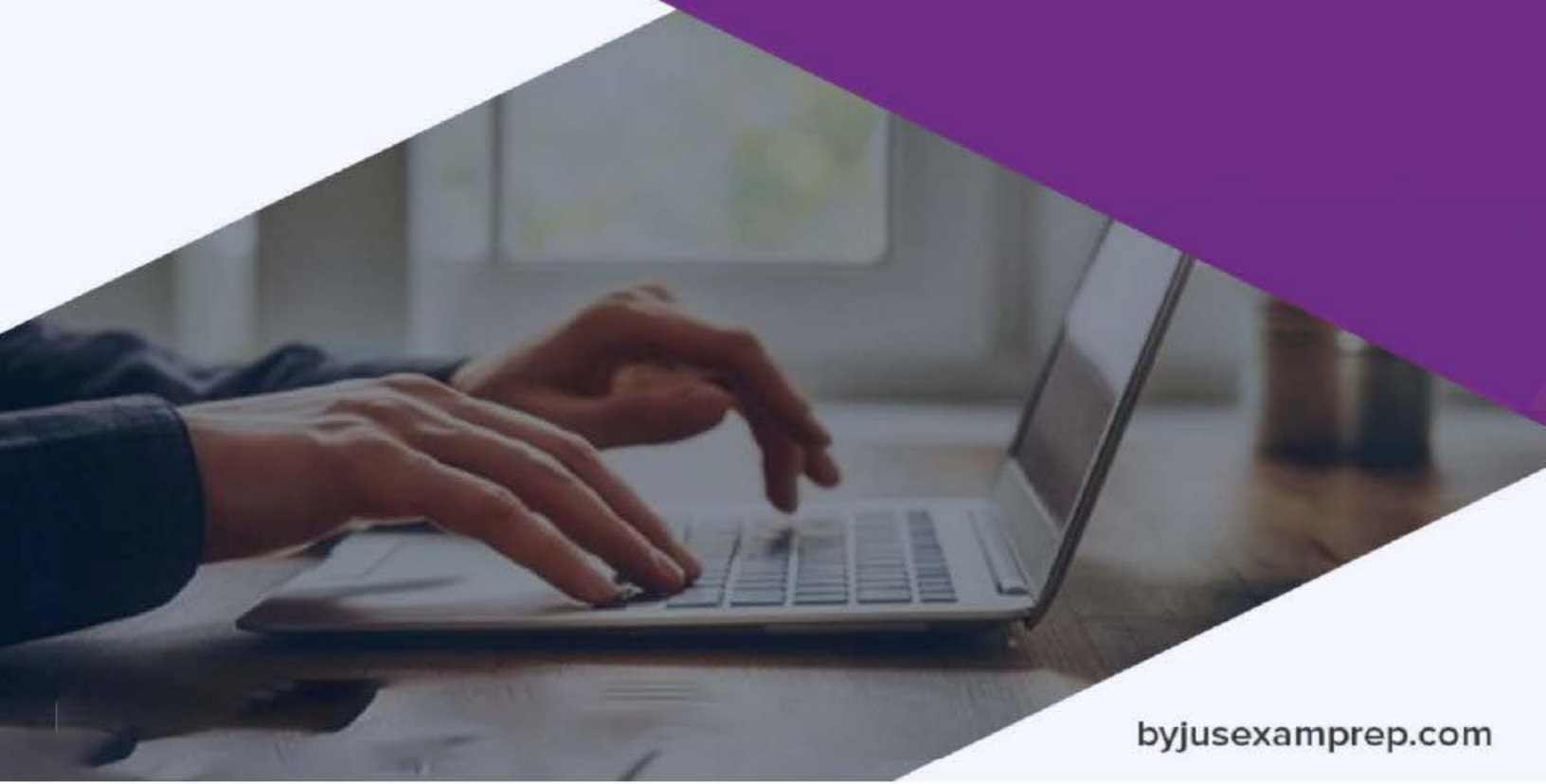

byjusexamprep.com

NTA - CMAT 2022 Examination
(Candidate Response Sheet)

Roll Number	2KK04000149
Name of the Candidate	SRINIVAS AKKAPEDDI
Examination Name	NTA CMAT APRIL 2022
Exam Date & Time	09-04-2022 03:00:00

Subject : CMAT QT SET01 Q1 13

Question ID:- 480

If 1/x is a positive fraction and 1/y is a negative fraction then which of the following statements are true

(A) 1/x +1/y is positive

(B) 1/x-1/y is positive

(C) x-y/xy is negative

(D) 1/xy is positive

(E) $1/x^2 - 1/y^2$ is positive

Choose the correct answer from the options given below:

Options:-

- Only (A) & (B) are true , Option ID :- 1917,
- Only (B) & (C) are true , Option ID :- 1918,
- Only (D) & (E) are true , Option ID :- 1919,
- Only (A) & (E) are true , Option ID :- 1920,

Answer Given:- Only (B) & (C) are true , Option ID : -1918

Question ID:- 471

If a 30 meter ladder is placed against a wall such that it just reaches the top of the wall, if the horizontal distance between

the wall and the base of the ladder is 1/3rd of the length of ladder, then the height of wall is :

Options:-

- 25 *meter* , Option ID :- 1881,
- $20\sqrt{2}$ *meter* , Option ID :- 1882,
- $20\sqrt{3}$ *meter* , Option ID :- 1883,
- 20 *meter* , Option ID :- 1884,

Answer Given:- $20\sqrt{2}$ *meter* , Option ID : -1882

Question ID:- 473

With an average speed of 40 km/hr, a train reaches its destination in time. If it goes with an average speed of 30 km/hr, it is late by 36 minutes. The total distance travelled by train is :

Options:-

- 72 km, Option ID :- 1889,
- 78 km, Option ID :- 1890,
- 60 km, Option ID :- 1891,
- 40 km, Option ID :- 1892,

Answer Given:- 72 km, Option ID : -1889

Question ID:- 481

Match List I with List II.

The following table embodies the details about the enrollment of students in five different activities namely Swimming, Singing, Drawing, Dancing and Handicraft in a School during the session 2020-21. A total number of 3000 students including 1750 girls have been enrolled in various activities in the school. Based on the data in the table, match the following :

Activity-wise Enrollment of Students

Activity	Percentage (%) of students enrolled (Out of 3000)	Percentage (%) of Girls enrolled (Out of 1750)

Swimming	16%	14%
Singing	21%	28%
Drawing	14%	16%
Dancing	24%	20%
Handicraft	25%	22%

List I	List II
(A) Boys enrolled in Singing and Handicraft taken together	(I) 735
(B) Girls enrolled in Swimming and Drawing taken together	(II) 525
(C) Girls enrolled in Singing and Drawing taken together	(III) 505
(D) Girls enrolled in Dancing and Handicraft taken together	(IV) 770

Choose the correct answer from the options given below:

Options:-

- (A)-(II), (B)-(III), (C)-(IV), (D)-(I) , Option ID :- 1921,
- (A)-(I), (B)-(IV), (C)-(III), (D)-(II) , Option ID :- 1922,
- (A)-(IV), (B)-(III), (C)-(II), (D)-(I) , Option ID :- 1923,
- (A)-(III), (B)-(II), (C)-(IV), (D)-(I) , Option ID :- 1924,

Answer Given:- (A)-(III), (B)-(II), (C)-(IV), (D)-(I) , Option ID : -1924

Question ID:- 476

In a bag there are 15 red balls and 10 green balls. Three balls are selected at random. The probability of selecting 2 red balls and 1 green ball is :

Options:-

- 21/46, Option ID :- 1901,
- 25/117, Option ID :- 1902,
- 3/25, Option ID :- 1903,
- 1/50, Option ID :- 1904,

Answer Given:- 21/46, Option ID : -1901

Question ID:- 479

In a local election between two candidates, one candidate got 55% of the total valid votes and was declared as winner. 15% of the votes were invalid. If the total number of votes polled were 15200, what were the valid votes of the loser :

Options:-

- 6840, Option ID :- 1913,
- 5800, Option ID :- 1914,
- 5814, Option ID :- 1915,
- 6216, Option ID :- 1916,

Answer Given:- 5814, Option ID : -1915

Question ID:- 474

Four sheep farmers rented a pasture, Anil grazed his 24 sheep for 3 months, Bimal 10 sheep for 5 months, Champak 35 sheep for 4 months and Damodar 21 sheep for 3 months,. If Anil's share of rent is Rs. 720, find the total rent of the pasture :

Options:-

- **Rs.3,200, Option ID :- 1893,**
- **Rs.3,250, Option ID :- 1894,**
- **Rs.2,300, Option ID :- 1895,**
- **Rs.4,000, Option ID :- 1896,**

Answer Given:- Rs.3,250, Option ID : -1894

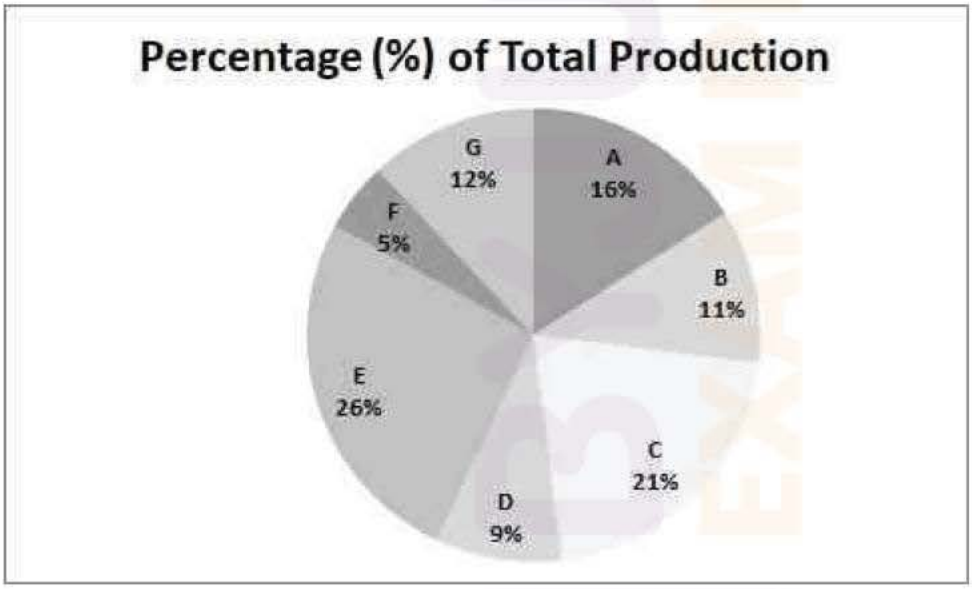

Question ID:- 472

The following pie chart embodies the details about the per cent production by seven different companies A-G with the total production for all companies at 1500 units.

(A) Companies A & G are producing more than 500 units
(B) Companies B & F are producing less than 250 units
(C) Companies C & E account for 705 units
(D) Companies D & G are producing less than 200 units
(E) Companies E, F & G account for 545 units
Choose the correct answer from the options given below:

Options:-

- **Only (A) & (B) are true, Option ID :- 1885,**
- **Only (B) & (C) are true, Option ID :- 1886,**
- **Only (D) & (E) are true, Option ID :- 1887,**
- **Only (A) & (E) are true, Option ID :- 1888,**

Answer Given:- Only (B) & (C) are true, Option ID : -1886

Question ID:- 469
If the cost price is 80% of the selling price, then what is the profit in percentage?
Options:-

- **20%, Option ID :- 1873,**
- **25%, Option ID :- 1874,**
- **16%, Option ID :- 1875,**
- **22.5%, Option ID :- 1876,**

Answer Given:- 25%, Option ID : -1874

Question ID:- 478
A man borrows Rs 4000 at 15% compound interest. At the end of each year he pays back Rs 1500. How much amount is required to pay at the end of third year to clear all his dues :
Options:-

- **Rs.775.75, Option ID :- 1909,**
- **Rs.973.85, Option ID :- 1910,**
- **Rs.1500, Option ID :- 1911,**
- **Rs.874.75, Option ID :- 1912,**

Answer Given:- Rs.874.75, Option ID : -1912

Question ID:- 475

In a batch of 50 students has ratio of Boys to Girls as 4:6. Average marks of Girls are 60 and Average marks of the batch is 62. Average Marks of Boys will be:

Options:-

- **61 , Option ID :- 1897,**
- **63 , Option ID :- 1898,**
- **62 , Option ID :- 1899,**
- **65 , Option ID :- 1900,**

Answer Given:- 65 , Option ID : -1900

Question ID:- 477

A copper wire having length of 243m and diameter 4 mm was melted to form a sphere. Find the diameter of the sphere :

Options:-

- 17 m, Option ID :- 1905,
- 18 cm, Option ID :- 1906,
- 15 cm, Option ID :- 1907,
- 20 cm, Option ID :- 1908,

Answer Given:- 18 cm, Option ID : -1906

Question ID:- 470

The average age of three friends is 20 years and their ages are in the proportion 2:3:5, the age of the oldest friend is :

Options:-

- 12 years, Option ID :- 1877,
- 18 years, Option ID :- 1878,
- 30 years, Option ID :- 1879,
- 40 years, Option ID :- 1880,

Answer Given:- 30 years, Option ID : -1879

Subject : CMAT QT SET01 Q14 16

Question ID:- 483

Consider the following table that shows the percentage (%) distribution of workforce of India and ratio of male to female workforce of India in different employment sectors during a given year. Total workforce in all the sectors put together is 60 lakhs. Based on the data contained in the table, answer the question :

Sector-wise Distribution of Workforce of India

Employment Sector	Workforce of India	
	Percentage (%) Distribution	Ratio of Male to Female (M : F)

Service (SE)	15%	3 : 2
Sales (SA)	12%	5 : 3
Construction and Maintenance(CM)	9%	5 : 4
Professional (PR)	18%	5 : 7
Management (MA)	21%	3 : 4
Production and Transport (PT)	19%	5 : 3
Others (OT)	6%	3 : 5

The number of male workforce in SA and MA sectors put together is approximately what percent of the total number of workforce in PT sector?

Options:-

- **82% , Option ID :- 1929,**
- **87% , Option ID :- 1930,**
- **89% , Option ID :- 1931,**
- **85% , Option ID :- 1932,**

Answer Given:- 87% , Option ID : -1930

Question ID:- 482

Consider the following table that shows the percentage (%) distribution of workforce of India and ratio of male to female workforce of India in different employment sectors during a given year. Total workforce in all the

sectors put together is 60 lakhs. Based on the data contained in the table, answer the question :

Sector-wise Distribution of Workforce of India

Employment Sector	Workforce of India	
	Percentage (%) Distribution	Ratio of Male to Female (M : F)
Service (SE)	15%	3 : 2
Sales (SA)	12%	5 : 3
Construction and Maintenance(CM)	9%	5 : 4
Professional (PR)	18%	5 : 7
Management (MA)	21%	3 : 4
Production and Transport (PT)	19%	5 : 3
Others (OT)	6%	3 : 5

The number of female workforce in SE and PR sectors put together is what percent of the number of male workforce in CM sector?

Options:-

- **330% , Option ID :- 1925,**

- 318% , Option ID :- 1926,
- 320% , Option ID :- 1927,
- 80% , Option ID :- 1928,

Answer Given:- 330% , Option ID : -1925

Question ID:- 484

Consider the following table that shows the percentage (%) distribution of workforce of India and ratio of male to female workforce of India in different employment sectors during a given year. Total workforce in all the sectors put together is 60 lakhs. Based on the data contained in the table, answer the question :

Sector-wise Distribution of Workforce of India

Employment Sector	Workforce of India	
	Percentage (%) Distribution	Ratio of Male to Female (M : F)
Service (SE)	15%	3 : 2
Sales (SA)	12%	5 : 3
Construction and Maintenance(CM)	9%	5 : 4
Professional (PR)	18%	5 : 7
Management (MA)	21%	3 : 4
Production and Transport (PT)	19%	5 : 3

Others (OT)	6%	3 : 5

The difference in the number of female workforce in SA and MA sectors put together and the number of female workforce in PT sector is :

Options:-

- **5.1 lakhs , Option ID :- 1933,**
- **7.5 lakhs , Option ID :- 1934,**
- **5.6 lakhs , Option ID :- 1935,**
- **13.2 lakhs , Option ID :- 1936,**

Answer Given:- 5.6 lakhs , Option ID : -1935

Subject : CMAT QT SET01 Q17 20

Question ID:- 487

one pipe can fill a tank three times as fast as another pipe. If the two pipes together can fill the tank in 36 minutes, then the slower pipe will take how much time to fill the tank alone?

Options:-

- **81 minutes, Option ID :- 1945,**
- **108 minutes, Option ID :- 1946,**
- **192 minutes, Option ID :- 1947,**
- **144 minutes, Option ID :- 1948,**

Answer Given:- 144 minutes, Option ID : -1948

Question ID:- 485

Given below are two statements:

Statement I : The set of numbers (7,8,9,a,b,10,8,7) has an arithmetic mean of 9 and mode(most frequently occurring number) as 8, Then a x b = 120.

Statement II : Let a and b be two positive integers such that a + b + a x b = 84, then a + b =20.

In the light of the above statements, choose the most appropriate answer from the options given below

Options:-

- **Both Statement I and Statement II are correct , Option ID :- 1937,**
- **Both Statement I and Statement II are incorrect , Option ID :- 1938,**
- **Statement I is correct but Statement II is incorrect , Option ID :- 1939,**
- **Statement I is incorrect but Statement II is correct , Option ID :- 1940,**

Answer Given:- Statement I is incorrect but Statement II is correct , Option ID : -1940

Question ID:- 488

A bag contains 6 red balls, 11 yellow balls and 5 pink balls. If two balls are drawn at a random from the bag, one after another. What is the probability that the first ball drawn was red and the second ball drawn was yellow in colour?

Options:-

- **3/14, Option ID :- 1949,**
- **5/7, Option ID :- 1950,**
- **2/7, Option ID :- 1951,**
- **1/14, Option ID :- 1952,**

Answer Given:- 2/7, Option ID : -1951

Question ID:- 486

If (x + y) = 3, xy = 2, then what is the value of $x^3 + y^3$:

Options:-

- **6 , Option ID :- 1941,**
- **7 , Option ID :- 1942,**
- **8 , Option ID :- 1943,**
- **9 , Option ID :- 1944,**

Answer Given:- 9 , Option ID : -1944

Subject : Logical Reas SET 01

Question ID:- 491
Complete the sequence: 24, __, 48, 63
Options:-

- **35, Option ID :- 1961,**
- **14, Option ID :- 1962,**
- **37, Option ID :- 1963,**
- **39, Option ID :- 1964,**

Answer Given:- 35, Option ID : -1961

Question ID:- 501
A,B,C,D,E and F are six members of a family. A is mother of B, who is the husband of D. F is the brother of one of the parents of C. D is the daughter in law of E and has no siblings. C is son of D. How is C related to A?
Options:-

- **Son, Option ID :- 2001,**
- **Grandson, Option ID :- 2002,**
- **Brother, Option ID :- 2003,**
- **Brother in law, Option ID :- 2004,**

Answer Given:- Grandson, Option ID : -2002

Question ID:- 490
Each of the five balls, such as Red, Blue, Yellow, Black and Green is of a different weight. It is known that:
(i) Black ball is heavier than the Red and Blue balls.
(ii) Yellow ball is lighter than the Red ball.
(iii) Blue ball is heavier than the Red and Green balls.
Which ball could be the lightest one?
Options:-

- **Only Green, Option ID :- 1957,**
- **Either Yellow or Green, Option ID :- 1958,**
- **Only Yellow, Option ID :- 1959,**

▪ Either Yellow or Red, Option ID :- 1960,
Answer Given:- Either Yellow or Green, Option ID : -1958

Question ID:- 497

A device classifies numbers according to the following criteria. The number must have
(A) The number has five digits
(B) First and last digits are perfect squares.
(C) The middle digit is an odd number and it is an addition of first and last digits.
(D) Second and fourth digits are the difference between first and third digits, third and fifth digits.
Which of the following number could be correct according to the conditions given above?

Options:-

▪14514 , Option ID :- 1985,

▪ 94514 , Option ID :- 1986,

▪ 44949 , Option ID :- 1987,

▪ 93524 , Option ID :- 1988,
Answer Given:- 14514 , Option ID : -1985

Question ID:- 507
Complete the series; FAQ, AQF, ____, FAQ, AQF
Options:-

▪QAF, Option ID :- 2025,

▪ QFA, Option ID :- 2026,

▪ FQA, Option ID :- 2027,

▪ AFQ, Option ID :- 2028,
Answer Given:- QFA, Option ID : -2026

Question ID:- 495
In a certain code language, '^' means 'is less than', '#' means 'is greater than' and '*' means 'is equal to' and given that a^b, c*d, and c#b, then which of the following is true?
Options:-

▪d;^Option ID :- 1977,

- b#d, Option ID :- 1978,
- a*c, Option ID :- 1979,
- a^b^c, Option ID :- 1980,

Answer Given:- a^b^c, Option ID : -1980

Question ID:- 492
Given below are two statements: one is labelled as Assertion (A) and the other is labelled as Reason (R)
Assertion (A) : Money can resolve most of our problems.
Reason (R) : We are living in a hierarchical society.
In the light of the above statements, choose the most appropriate answer from the options given below
Options:-

- Both (A) and (R) are correct and (R) is the correct explanation of (A), Option ID :- 1965,
- Both (A) and (R) are correct but (R) is NOT the correct explanation of (A), Option ID :- 1966,
- (A) is correct but (R) is not correct, Option ID :- 1967,
- (A) is not correct but (R) is correct, Option ID :- 1968,

Answer Given:- Both (A) and (R) are correct but (R) is NOT the correct explanation of (A), Option ID : -1966

Question ID:- 498
Find the odd one among the following:
Options:-

- Cabbage, Option ID :- 1989,
- Potato, Option ID :- 1990,
- Onion, Option ID :- 1991,
- Lettuce, Option ID :- 1992,

Answer Given:- Potato, Option ID : -1990

Question ID:- 504
In a college 200 students are randomly chosen. 140 like tea and 120 like Coffee and 70 like both tea and coffee. How many like neither tea nor coffee?
Options:-

- 20, Option ID :- 2013,
- 30, Option ID :- 2014,
- 50, Option ID :- 2015,
- 10, Option ID :- 2016,

Answer Given:- 10, Option ID : -2016

Question ID:- 489

B, C, D, E, G, H are six persons sitting in a row, not necessarily in the same order. Two persons are sitting between C and G. C is placed to the immediate left of B. D is the first one in the row. C and H are not sitting together. Which one/ones of the following represent/s the correct arrangement of their sitting?

(A) D, H, G, E, B, C
(B) D, C, B, H, G, E
(C) D, G, H, E, C, B
(D) D, G, E, H, C, B

Options:-

- Arrangement (A) & (B) are correct., Option ID :- 1953,
- Arrangement (B) & (C) are correct., Option ID :- 1954,
- Arrangement (C) & (D) are correct., Option ID :- 1955,
- Arrangement (D) & (A) are correct., Option ID :- 1956,

Answer Given:- Arrangement (B) & (C) are correct., Option ID : -1954

Question ID:- 499

Select the pair which has following type of relationship;
Circle: Circumference

Options:-

- Square : Area, Option ID :- 1993,
- Cylinder : Volume, Option ID :- 1994,
- Rectangle : Perimeter, Option ID :- 1995,
- Prism : Sides, Option ID :- 1996,

Answer Given:- Rectangle : Perimeter, Option ID : -1995

Question ID:- 506

At 3'O Clock, if Hour hand points towards West, in which direction will the minute hand points at 7.45 p.m.

Options:-

- **West, Option ID :- 2021,**
- **East, Option ID :- 2022,**
- **South, Option ID :- 2023,**
- **South East, Option ID :- 2024,**

Answer Given:- East, Option ID : -2022

Question ID:- 508

A statement is followed by assumption I and II. An assumption is supposed to be taken for granted. Consider the statement and the assumptions and decide which of the assumptions is implicit in the statement.

Statement : The Government has decided to relocate all the brick kilns away from the city.

Assumption I : Pollution in the city is being caused only because of the brick Kilns in the city

Assumption II : Workers shall be able to travel daily to the new site of Brick Kilns

Options:-

- **Only assumption I is implicit, Option ID :- 2029,**
- **Only assumption II is implicit, Option ID :- 2030,**
- **Either assumption I or assumption II is implicit, Option ID :- 2031,**
- **Neither of the assumption is implicit, Option ID :- 2032,**

Answer Given:- Only assumption II is implicit, Option ID : -2030

Question ID:- 496

144 is related to 77 in the same way as 168 is related to_____.

Options:-

- **87, Option ID :- 1981,**
- **88, Option ID :- 1982,**
- **65, Option ID :- 1983,**

- 89, Option ID :- 1984,

Answer Given:- 89, Option ID : -1984

Question ID:- 503

Complete the series; DIT, GMQ, KQM, PUH,____

Options:-

- VYB, Option ID :- 2009,
- UYB, Option ID :- 2010,
- VXC, Option ID :- 2011,
- TUJ, Option ID :- 2012,

Answer Given:- VYB, Option ID : -2009

Question ID:- 505

Six students P,Q,R,S,T and U are sitting around a Hexagonal table each at one corner and facing the center of hexagon. P is second to the left of U, Q is neighbor of R and S. T is second to the left of S. Who is on the right of R?

Options:-

- Q, Option ID :- 2017,
- P, Option ID :- 2018,
- S, Option ID :- 2019,
- U, Option ID :- 2020,

Answer Given:- P, Option ID : -2018

Question ID:- 500

Ram travelled towards East from his office. After travelling 10 Km, he took a right turn and covered 2 km. Then he took a 45 Degree turn in clockwise direction and travels 3 km. In which direction is he travelling now?

Options:-

- North East, Option ID :- 1997,
- North, Option ID :- 1998,
- South West, Option ID :- 1999,
- South East, Option ID :- 2000,

Answer Given:- South West, Option ID : -1999

Question ID:- 502

In the following question, an assertion is followed by two reasons R1 and R2. Read the assertion and the reasons and find which of the reasons is possible.
Assertion : The 10th class result is very poor this year.
R1 : Number of students in 10th class have increased considerably
R2 : The students of 10th class belong to different sections of society.

Options:-

▪Only R1 is possible reason , Option ID :- 2005,

▪ Only R2 is possible reason , Option ID :- 2006,

▪ Neither R1 nor R2 are the reasons , Option ID :- 2007,

▪ If both R1 and R2 are the possible reasons , Option ID :- 2008,
Answer Given:- Neither R1 nor R2 are the reasons , Option ID : -2007

Question ID:- 494
Suraj walked 6 m facing towards the west, then he took a left turn and walked a distance of 8 m. He then took a right turn and walked a distance of 6 m. He then walked for 10 m in the north-east direction. Approximately, how far is he from the starting point?
Options:-

▪8 m, Option ID :- 1973,

▪ 10 m, Option ID :- 1974,

▪ 6 m, Option ID :- 1975,

▪ 2 m, Option ID :- 1976,
Answer Given:- 2 m, Option ID : -1976

Question ID:- 493
A is the sister of B's father-in-law. A and C are siblings. D is the husband of B. How is D related to A?
Options:-

▪Sister-in-law, Option ID :- 1969,

- Brother, Option ID :- 1970,
- Aunt, Option ID :- 1971,
- Mother-in-law, Option ID :- 1972,

Answer Given:- Aunt, Option ID : -1971

Subject : LC SET 01 Q41_Q49

Question ID:- 510

Pick the appropriate meaning of the underlined phrase in the following sentence: "You can be happy only when follow the golden mean."

Options:-

- opulent way of life , Option ID :- 2037,
- middle path , Option ID :- 2038,
- golden path , Option ID :- 2039,
- meanness , Option ID :- 2040,

Answer Given:- middle path , Option ID : -2038

Question ID:- 517
The word "veteran" means:
Options:-

- A person who has fought elections, Option ID :- 2065,
- A person who treats animals, Option ID :- 2066,
- A person who has long experience, Option ID :- 2067,
- A person who lives on vegetables, Option ID :- 2068,

Answer Given:- A person who has long experience, Option ID : -2067

Question ID:- 511

Pick the correct option:

(I) It is nothing else than pride.

(II) It is nothing else but pride.

Options:-

- (I) is correct but (II) is incorrect , Option ID :- 2041,
- (I) is incorrect but (II) is correct , Option ID :- 2042,
- Both (I) & (II) are correct , Option ID :- 2043,
- Both (I) & (II) are incorrect , Option ID :- 2044,

Answer Given:- (I) is incorrect but (II) is correct , Option ID : -2042

Question ID:- 514
Please fill the blanks with the help of correct word from pairs given below and complete the sentence:
(elicit / illicit; council / counsel; hoard / horde; dependents/defendants)
(a) He was charged with _____ sale of narcotics.
(b) The Chief Minister was given a _____ to keep off the epidemic.
(c) A _____ of terrorists have attacked the army base.
(d) The _____ of the university employees are granted full free-fellowship.

Options:-

- (a) Elicit; (b) Council; (c) Hoard; (d) Dependents, Option ID :- 2053,
- (a) Illicit; (b) Council; (c) Horde; (d) Defendants, Option ID :- 2054,
- (a) Elicit; (b) Counsel; (c) Hoard; (d) Defendants, Option ID :- 2055,
- (a) Illicit; (b) Counsel; (c) Horde; (d) Dependents, Option ID :- 2056,

Answer Given:- (a) Illicit; (b) Counsel; (c) Horde; (d) Dependents, Option ID : -2056

Question ID:- 513
Pick the correct sentence:

Options:-

- He made a fool of certainly himself., Option ID :- 2049,
- Certainly he made a fool of himself., Option ID :- 2050,
- Certainly a fool he made of himself., Option ID :- 2051,

- He made a certainly fool of himself., Option ID :- 2052,

Answer Given:- Certainly he made a fool of himself., Option ID : -2050

Question ID:- 516

Pick the appropriate meaning of the underlined idiom in the following sentence:

"The lease of our premises has run out."

Options:-

- Enfeebled , Option ID :- 2061,
- Expired , Option ID :- 2062,
- Increased , Option ID :- 2063,
- Prolonged , Option ID :- 2064,

Answer Given:- Expired , Option ID : -2062

Question ID:- 509

Pick the appropriate meaning of the underlined phrase in the following sentence:

"In market economy capital gets lion's share in production."

Options:-

- adequate part , Option ID :- 2033,
- lesser part , Option ID :- 2034,
- larger part , Option ID :- 2035,
- None of these , Option ID :- 2036,

Answer Given:- larger part , Option ID : -2035

Question ID:- 512
Choose the option which is opposite in meaning to the following word: *Intrepid*

Options:-

- Amiable, Option ID :- 2045,
- Fiendish, Option ID :- 2046,

- Tranquil, Option ID :- 2047,
- Cowardly, Option ID :- 2048,

Answer Given:- Fiendish, Option ID : -2046

Question ID:- 515
Pick the synonym of "confess":
Options:-

- Agree, Option ID :- 2057,
- Admit, Option ID :- 2058,
- Understand, Option ID :- 2059,
- Decide, Option ID :- 2060,

Answer Given:- Admit, Option ID : -2058

Subject : LC SET 01 Q50_Q53

Question ID:- 519

Read the following passage and answer the question that follow:
Urbanization – the demographic shift from country to city – began with industrialization, and it has not let up. In 1900, fewer than 15 percent of the world's population lived in cities. Fifty years later, that number had doubled to 30 percent of the world's population of 750 million. By 2000, 2.9 billion people, or 47 percent of the world's population, were living in urban areas, with the greatest growth occurring in Africa, Asia, and Latin America. In 2007, for the first time in history, the urban population exceeded 50 percent, and by 2050, according to World Health Organization (WHO), seven out of ten people will call urban areas home....
Contrary to common belief, fewer than 10 percent of urban dwellers are residents of megacities with populations of over ten million. A megacity consists of the city proper and its adjoining suburban centers. An example is the New York-Newark aggregation, which in 1950 was the world's only megacity; by 2011, it was the sixth largest of 21 megacities. The population of Greater Tokyo, the world's largest urban area and home to 36.7 million residents, is forecast to exceed 37 million by 2020.Megaciites Mumbai, Delhi, Dhaka, and Lagos, which do not yet appear on the Top Ten list, are

steadily moving up the ladder. About half of the world's urban dwellers live in cities of under half a million people, and these cities continue to outpace megacities in growth.
While the benefits of developed infrastructure, public transportation system, employment opportunities, better health care, and education, plus a wide range of services, make cities the place to live, work, and enjoy, they are plagued with enormous problems. As engines of growth, cities have also become engines of pollution, traffic congestion, waste production, and environmental destruction....
In the 1960s, the concept of urban ecology emerged from the growing awareness of cities' impact on the environment. In 1975, the nonprofit organization Urban Ecology was founded in Berkeley, California, with the purpose of rebuilding cities in balance with nature. The 1992 Earth Summit in Rio de Janeiro established Agenda 21, a plan for the sustainable development of cities, and in 2002, 1,200 representatives (including 200 slum dwellers) from 80 countries participated in the first World Urban Forum, making urban ecology and sustainable eco-cities based on environment, economy, education, equity more than just a nice idea.

Match each of the following meanings with the corresponding underlined words / phrases in the numbered items below:
(i) Reaching a higher position
(ii) Seriously suffering from
(iii) The absolute best
(iv) Something not very practical
_____ A. "Megacities Mumbai, Delhi, Dhaka, and Lagos, which do not yet appear on the Top Ten list, are steadily moving up the ladder."
_____ B. "... the benefits of developed infrastructure, public transportation system, employment opportunities, better health care, and education, plus a wide range of services, make cities the place to live, work, and enjoy...."
_____ C. "... they are plagued with enormous problems."
_____ D. "... making urban ecology and sustainable eco-cities based on environment, economy, education, equity more than just a nice idea."
Options:

Options:-

▪A-(i); B-(ii); C-(iii); D-(iv) , Option ID :- 2073,

- A-(iv); B-(iii); C-(ii); D-(i) , Option ID :- 2074,
- A-(i); B-(iii); C-(ii); D-(iv) , Option ID :- 2075,
- A-(iii); B-(ii); C-(iv); D-(i) , Option ID :- 2076,

Answer Given:- A-(i); B-(iii); C-(ii); D-(iv) , Option ID : -2075

Question ID:- 520

Read the following passage and answer the question that follow:

Urbanization – the demographic shift from country to city – began with industrialization, and it has not let up. In 1900, fewer than 15 percent of the world's population lived in cities. Fifty years later, that number had doubled to 30 percent of the world's population of 750 million. By 2000, 2.9 billion people, or 47 percent of the world's population, were living in urban areas, with the greatest growth occurring in Africa, Asia, and Latin America. In 2007, for the first time in history, the urban population exceeded 50 percent, and by 2050, according to World Health Organization (WHO), seven out of ten people will call urban areas home....

Contrary to common belief, fewer than 10 percent of urban dwellers are residents of megacities with populations of over ten million. A megacity consists of the city proper and its adjoining suburban centers. An example is the New York-Newark aggregation, which in 1950 was the world's only megacity; by 2011, it was the sixth largest of 21 megacities. The population of Greater Tokyo, the world's largest urban area and home to 36.7 million residents, is forecast to exceed 37 million by 2020.Megaciites Mumbai, Delhi, Dhaka, and Lagos, which do not yet appear on the Top Ten list, are steadily moving up the ladder. About half of the world's urban dwellers live in cities of under half a million people, and these cities continue to outpace megacities in growth.

While the benefits of developed infrastructure, public transportation system, employment opportunities, better health care, and education, plus a wide range of services, make cities the place to live, work, and enjoy, they are plagued with enormous problems. As engines of growth, cities have also become engines of pollution, traffic congestion, waste production, and environmental destruction....

In the 1960s, the concept of urban ecology emerged from the growing awareness of cities' impact on the environment. In

1975, the nonprofit organization Urban Ecology was founded in Berkeley, California, with the purpose of rebuilding cities in balance with nature. The 1992 Earth Summit in Rio de Janeiro established Agenda 21, a plan for the sustainable development of cities, and in 2002, 1,200 representatives (including 200 slum dwellers) from 80 countries participated in the first World Urban Forum, making urban ecology and sustainable eco-cities based on environment, economy, education, equity more than just a nice idea.

Indicate which of the two statements in the following pairs contains a main idea (M) and which contains a supporting details (SD)?
(I) _____ Tokyo is the world's largest megacity.
(II) _____ Megacities are growing, but not as rapidly as smaller cities.
Options:

Options:-

- I – M & II – SD , Option ID :- 2077,
- I – SD & II – M , Option ID :- 2078,
- I & II both M , Option ID :- 2079,
- I & II both SD , Option ID :- 2080,

Answer Given:- I & II both SD , Option ID : -2080

Question ID:- 518

Read the following passage and answer the question that follow:
Urbanization – the demographic shift from country to city – began with industrialization, and it has not let up. In 1900, fewer than 15 percent of the world's population lived in cities. Fifty years later, that number had doubled to 30 percent of the world's population of 750 million. By 2000, 2.9 billion people, or 47 percent of the world's population, were living in urban areas, with the greatest growth occurring in Africa, Asia, and Latin America. In 2007, for the first time in history, the urban population exceeded 50 percent, and by 2050, according to World Health Organization (WHO), seven out of ten people will call urban areas home....
Contrary to common belief, fewer than 10 percent of urban dwellers are residents of megacities with populations of over

ten million. A megacity consists of the city proper and its adjoining suburban centers. An example is the New York-Newark aggregation, which in 1950 was the world's only megacity; by 2011, it was the sixth largest of 21 megacities. The population of Greater Tokyo, the world's largest urban area and home to 36.7 million residents, is forecast to exceed 37 million by 2020.Megaciites Mumbai, Delhi, Dhaka, and Lagos, which do not yet appear on the Top Ten list, are steadily moving up the ladder. About half of the world's urban dwellers live in cities of under half a million people, and these cities continue to outpace megacities in growth.
While the benefits of developed infrastructure, public transportation system, employment opportunities, better health care, and education, plus a wide range of services, make cities the place to live, work, and enjoy, they are plagued with enormous problems. As engines of growth, cities have also become engines of pollution, traffic congestion, waste production, and environmental destruction....
In the 1960s, the concept of urban ecology emerged from the growing awareness of cities' impact on the environment. In 1975, the nonprofit organization Urban Ecology was founded in Berkeley, California, with the purpose of rebuilding cities in balance with nature. The 1992 Earth Summit in Rio de Janeiro established Agenda 21, a plan for the sustainable development of cities, and in 2002, 1,200 representatives (including 200 slum dwellers) from 80 countries participated in the first World Urban Forum, making urban ecology and sustainable eco-cities based on environment, economy, education, equity more than just a nice idea.

Megacities are classified according to _____.

Options:-

- population , Option ID :- 2069,
- territorial area , Option ID :- 2070,
- their ecological footprint , Option ID :- 2071,
- their GDP , Option ID :- 2072,

Answer Given:- population , Option ID : -2069

Question ID:- 521

Read the following passage and answer the question that

follow:
Urbanization – the demographic shift from country to city – began with industrialization, and it has not let up. In 1900, fewer than 15 percent of the world's population lived in cities. Fifty years later, that number had doubled to 30 percent of the world's population of 750 million. By 2000, 2.9 billion people, or 47 percent of the world's population, were living in urban areas, with the greatest growth occurring in Africa, Asia, and Latin America. In 2007, for the first time in history, the urban population exceeded 50 percent, and by 2050, according to World Health Organization (WHO), seven out of ten people will call urban areas home....
Contrary to common belief, fewer than 10 percent of urban dwellers are residents of megacities with populations of over ten million. A megacity consists of the city proper and its adjoining suburban centers. An example is the New York-Newark aggregation, which in 1950 was the world's only megacity; by 2011, it was the sixth largest of 21 megacities. The population of Greater Tokyo, the world's largest urban area and home to 36.7 million residents, is forecast to exceed 37 million by 2020.Megaciites Mumbai, Delhi, Dhaka, and Lagos, which do not yet appear on the Top Ten list, are steadily moving up the ladder. About half of the world's urban dwellers live in cities of under half a million people, and these cities continue to outpace megacities in growth.
While the benefits of developed infrastructure, public transportation system, employment opportunities, better health care, and education, plus a wide range of services, make cities the place to live, work, and enjoy, they are plagued with enormous problems. As engines of growth, cities have also become engines of pollution, traffic congestion, waste production, and environmental destruction....
In the 1960s, the concept of urban ecology emerged from the growing awareness of cities' impact on the environment. In 1975, the nonprofit organization Urban Ecology was founded in Berkeley, California, with the purpose of rebuilding cities in balance with nature. The 1992 Earth Summit in Rio de Janeiro established Agenda 21, a plan for the sustainable development of cities, and in 2002, 1,200 representatives (including 200 slum dwellers) from 80 countries participated in the first World Urban Forum, making urban ecology and sustainable eco-cities based on environment, economy, education, equity more than just a nice idea.

What does the phrasal verb "let up" means in the first sentence:

Options:-

- **to come to an end , Option ID :- 2081,**
- **to be less successful , Option ID :- 2082,**
- **not to be working , Option ID :- 2083,**
- **to be less strong , Option ID :- 2084,**

Answer Given:- to come to an end , Option ID : -2081

Subject : LC SET 01 Q54_Q60

Question ID:- 527
Choose the correct order of the sentence to create a meaning out of PQRS set:
This work
P: there emerges a picture spread over three generations
Q: which depicts the rapidity of change
R: devotees form a considerable amount of attention to local detail,
S: and from such a realistic perspective
Codes:

Options:-

- **PQRS, Option ID :- 2105,**
- **RSPQ, Option ID :- 2106,**
- **SQPR, Option ID :- 2107,**
- **QSPR, Option ID :- 2108,**

Answer Given:- RSPQ, Option ID : -2106

Question ID:- 528
Choose the correct alternative to replace the italicized phrase in the following sentence. In case no improvement is needed, option '4' is the answer.
I cannot force her *to marrying.*

Options:-

- **to marry, Option ID :- 2109,**
- **in marrying, Option ID :- 2110,**

- for marry, Option ID :- 2111,
- No improvement needed, Option ID :- 2112,

Answer Given:- to marry, Option ID : -2109

Question ID:- 525

Choose the correct preposition to complete the sentence:

Roopam hasn't seen her father_____ last September.

Options:-

- on , Option ID :- 2097,
- in , Option ID :- 2098,
- for , Option ID :- 2099,
- since , Option ID :- 2100,

Answer Given:- since , Option ID : -2100

Question ID:- 522
Find the correctly spelt word.
Options:-

- Klaptomania, Option ID :- 2085,
- Klepptomania, Option ID :- 2086,
- Kleptemania, Option ID :- 2087,
- Kleptomania, Option ID :- 2088,

Answer Given:- Kleptomania, Option ID : -2088

Question ID:- 524

Identify the correct direct speech form of the following sentence:

My teacher told me that I am not working hard.

Options:-

- My teacher told to me, "You are not working hard." , Option ID :- 2093,

- My teacher said, "You are not working hard." , Option ID :- 2094,
- My teacher said to him, "I am not working hard." , Option ID :- 2095,
- My teacher said to me, "You are not working hard." , Option ID :- 2096,

Answer Given:- My teacher said, "You are not working hard." , Option ID : -2094

Question ID:- 523

Select the pair which has the same relationship as the pair below:

Whale: Pod

Options:-

- Wolf: Pack , Option ID :- 2089,
- Plant: Sprout , Option ID :- 2090,
- Hand: Fingers , Option ID :- 2091,
- Car: Garage , Option ID :- 2092,

Answer Given:- Wolf: Pack , Option ID : -2089

Question ID:- 526

Choose the correct verb form to fill in the blanks:

That there would be thunderstorm today was _____by the weather experts.

Options:-

- foretold , Option ID :- 2101,
- foreteld , Option ID :- 2102,
- fortelling , Option ID :- 2103,
- foretell , Option ID :- 2104,

Answer Given:- foretold , Option ID : -2101

Subject : General Awar SET 01

Question ID:- 548

Match List I with List II

List I	List II
(A) P.V. Sindhu	(i) Shooting
(B) Lovlina Borgohain	(ii) Wrestler
(C) Ravi Kumar Dahiya	(iii) Badminton
(D) Gagan Narang	(iv) Boxing

Choose the correct answer from the options given below:

Options:-

- **(A)-(ii), (B)-(iv), (C)-(i), (D)-(iii) , Option ID :- 2189,**
- **(A)-(iii), (B)-(iv), (C)-(ii), (D)-(i) , Option ID :- 2190,**
- **(A)-(ii), (B)-(iii), (C)-(i), (D)-(iv) , Option ID :- 2191,**
- **(A)-(ii), (B)-(iii), (C)-(iv), (D)-(i) , Option ID :- 2192,**

Answer Given:- (A)-(iii), (B)-(iv), (C)-(ii), (D)-(i) , Option ID : -2190

Question ID:- 539
Given below are two statements:
Statement I : Bodo is one of the scheduled languages of India.
Statement II : Nepali is one of the scheduled languages of India.
In the light of the above statements, choose the most appropriate answer from the options given below
Options:-

- Both Statement I and Statement II are correct, Option ID :- 2153,
- Both Statement I and Statement II are incorrect, Option ID :- 2154,
- Statement I is correct but Statement II is incorrect, Option ID :- 2155,
- Statement I is incorrect but Statement II is correct, Option ID :- 2156,

Answer Given:- Statement I is correct but Statement II is incorrect, Option ID : -2155

Question ID:- 543

Change in Seasons occur due to

(A) Earth's rotation

(B) Earth's Revolution

(C) Inclination of Earth axis

Choose the correct options from the options given below:

Options:-

- (A) and (B) only, Option ID :- 2169,
- (B) and (C) only, Option ID :- 2170,
- (A) and (C) only, Option ID :- 2171,
- (A), (B) and (C), Option ID :- 2172,

Answer Given:- (B) and (C) only, Option ID : -2170

Question ID:- 545

Choose the correct chronological sequence of the following:-

(A) Gandhi-Irwin Pact

(B) Nehru Report

(C) Non-Cooperation Movement

(D) Quit India Movement

Options:-

- (C), (D), (A), (B) , Option ID :- 2177,
- (C), (B), (A), (D) , Option ID :- 2178,
- (B), (C), (D), (A) , Option ID :- 2179,
- (B), (C), (A), (D) , Option ID :- 2180,

Answer Given:- (C), (B), (A), (D) , Option ID : -2178

Question ID:- 534

The total number of Judges of International Court of Justice is

Options:-

- 10, Option ID :- 2133,
- 12, Option ID :- 2134,
- 15, Option ID :- 2135,
- 18, Option ID :- 2136,

Answer Given:- 12, Option ID : -2134

Question ID:- 533

Who among the following rulers belongs to Slave Dynasty?

Options:-

- Shershah Suri , Option ID :- 2129,
- Muhammed Ghori , Option ID :- 2130,
- Shams-ud-din Iltutmish , Option ID :- 2131,
- Humayun , Option ID :- 2132,

Answer Given:- Shershah Suri , Option ID : -2129

Question ID:- 529

Who among the following was a French journalist and novelist known for his series of 20 novels collectively known as Les Rougon-Macquart?

Options:-

- Jean Paul Sartre, Option ID :- 2113,
- Albert Camus, Option ID :- 2114,
- Jean Baudrillard, Option ID :- 2115,

- Emile Zola, Option ID :- 2116,

Answer Given:- Jean Paul Sartre, Option ID : -2113

Question ID:- 541

Given below are two statements:
Statement I : Our lungs have two parts – the left and right lungs.
Statement II : structurally two parts of the lungs are different from each other.
In the light of the above statements, choose the most appropriate answer from the options given below

Options:-

- Both Statement I and Statement II are correct , Option ID :- 2161,
- Both Statement I and Statement II are incorrect , Option ID :- 2162,
- Statement I is correct but Statement II is incorrect , Option ID :- 2163,
- Statement I is incorrect but Statement II is correct , Option ID :- 2164,

Answer Given:- Both Statement I and Statement II are incorrect , Option ID : -2162

Question ID:- 538
Which of the following is true regarding Vehicle Scrapping Policy recently announced by the Centre?
Options:-

- State governments have been advised to offer road tax rebate up to 25% for personal vehicles and manufacturers to provide 5% discount on purchase of a new vehicle against the scrapping certificate., Option ID :- 2149,
- State governments have been advised to offer road tax rebate up to 50% for personal vehicles and manufacturers to provide 10% discount on purchase of a new vehicle against the scrapping certificate., Option ID :- 2150,
- State governments have been advised to offer road tax rebate up to 33% for personal vehicles and manufacturers to

provide 7% discount on purchase of a new vehicle against the scrapping certificate., Option ID :- 2151,

- State governments have been advised to offer road tax rebate up to 40% for personal vehicles and manufacturers to provide 3% discount on purchase of a new vehicle against the scrapping certificate., Option ID :- 2152,

Answer Given:- State governments have been advised to offer road tax rebate up to 25% for personal vehicles and manufacturers to provide 5% discount on purchase of a new vehicle against the scrapping certificate., Option ID : -2149

Question ID:- 547

Match List I with List II.

List I(Constitutional Provisions)	List II(Adopted from)
(A) Charter of Fundamental Rights	(i) Soviet Constitution
(B) The Idea of Residual Powers	(ii) Canadian Constitution
(C) The Planning Commission and Five year Plan	(iii) United States Constitution
(D) Enunciation of Directive Principles of State Policy	(iv) Irish Constitution

Choose the correct answer from the options given below:

Options:-

- (A)-(i), (B)-(iv), (C)-(ii), (D)-(iii) , Option ID :- 2185,
- (A)-(iv), (B)-(i), (C)-(ii), (D)-(iii) , Option ID :- 2186,
- (A)-(ii), (B)-(i), (C)-(iv), (D)-(iii) , Option ID :- 2187,
- (A)-(iii), (B)-(ii), (C)-(i), (D)-(iv) , Option ID :- 2188,

Answer Given:- (A)-(iv), (B)-(i), (C)-(ii), (D)-(iii) , Option ID : -2186

Question ID:- 531

In banking sector GNPA refers to?

Options:-

- Gross Non-performing Advances, Option ID :- 2121,
- Gross National Performing Assets, Option ID :- 2122,
- Gross National Productive Assets, Option ID :- 2123,
- Gratuitous Non-performing Advances, Option ID :- 2124,

Answer Given:- Gross Non-performing Advances, Option ID : -2121

Question ID:- 542
Given below are two statements:
Statement I : Indian Constitution uses the word 'minority' to mean 'any sections of citizens' having a distinct language, script or culture.
Statement II : This may be a whole community living within a majority community.
In the light of the above statements, choose the correct answer from the options given below

Options:-

- Both Statement I and Statement II are true, Option ID :- 2165,
- Both Statement I and Statement II are false, Option ID :- 2166,
- Statement I is true but Statement II is false, Option ID :- 2167,
- Statement I is false but Statement II is true, Option ID :- 2168,

Answer Given:- Both Statement I and Statement II are true, Option ID : -2165

Question ID:- 532
The term butterfly is associated with

Options:-

- Kabaddi, Option ID :- 2125,
- Boxing, Option ID :- 2126,
- Swimming, Option ID :- 2127,
- Wrestling, Option ID :- 2128,

Answer Given:- Swimming, Option ID : -2127

Question ID:- 530
Which form of Indian dance shows influence of Persian culture?
Options:-

- **Bhangra, Option ID :- 2117,**
- **Kathak, Option ID :- 2118,**
- **Rangma, Option ID :- 2119,**
- **Chhau, Option ID :- 2120,**

Answer Given:- Bhangra, Option ID : -2117

Question ID:- 535
Article 356 of the Constitution of India provides for
Options:-

- **Reservation of the jobs for backward classes, Option ID :- 2137,**
- **Protection of religious monument, Option ID :- 2138,**
- **Imposition of President's rule in a State, Option ID :- 2139,**
- **Right to Education, Option ID :- 2140,**

Answer Given:- Right to Education, Option ID : -2140

Question ID:- 537
The first country to be labelled as 'banana Republic' was
Options:-

- **Bermuda, Option ID :- 2145,**
- **Honduras, Option ID :- 2146,**
- **El Salvador, Option ID :- 2147,**
- **Haiti, Option ID :- 2148,**

Answer Given:- Bermuda, Option ID : -2145

Question ID:- 544

Prof. Amartya Sen was honoured with
(A) UNESCO PEACE Prize
(B) BHARAT RATNA

(C) NOBEL PRIZE
Choose the correct options from the options given below:

Options:-

- **(A) and (B) only , Option ID :- 2173,**
- **(B) and (C) only , Option ID :- 2174,**
- **(A) and (C) only , Option ID :- 2175,**
- **(A), (B) and (C) , Option ID :- 2176,**

Answer Given:- (B) and (C) only , Option ID : -2174

Question ID:- 536
On what does the dollar-rupee exchange rate in India depend ?

Options:-

- **Demand-supply equilibrium, Option ID :- 2141,**
- **Monetary Policy of RBI, Option ID :- 2142,**
- **Government control, Option ID :- 2143,**
- **The stock market fluctuations, Option ID :- 2144,**

Answer Given:- Demand-supply equilibrium, Option ID : -2141

Question ID:- 546

Match List I with List II.

List I	List II
(A) The Northernmost Point	(i) Siachen Glacier
(B) The Southernmost Point	(ii) Kibithu
(C) The Easternmost Point	(iii) Sir Creek

(D) The Westernmost Point	(iv) Indira Point

Choose the correct answer from the options given below:

Options:-

- **(A)-(i), (B)-(iv), (C)-(ii), (D)-(iii) , Option ID :- 2181,**
- **(A)-(iv), (B)-(i), (C)-(ii), (D)-(iii) , Option ID :- 2182,**
- **(A)-(ii), (B)-(i), (C)-(iv), (D)-(iii) , Option ID :- 2183,**
- **(A)-(iii), (B)-(ii), (C)-(i), (D)-(iv) , Option ID :- 2184,**

Answer Given:- (A)-(i), (B)-(iv), (C)-(ii), (D)-(iii) , Option ID : -2181

Question ID:- 540
Given below are two statements:
Statement I : Food is cooked in pressure cooker quickly because it retains heat for a longer period.
Statement II : Food is cooked in pressure cooker quickly because boiling point of water increases.
In the light of the above statements, choose the correct answer from the options given below

Options:-

- **Both Statement I and Statement II are true, Option ID :- 2157,**
- **Both Statement I and Statement II are false, Option ID :- 2158,**
- **Statement I is true but Statement II is false, Option ID :- 2159,**
- **Statement I is false but Statement II is true, Option ID :- 2160,**

Answer Given:- Both Statement I and Statement II are true, Option ID : -2157

Subject : Innov n Entrepe SET 01

Question ID:- 557
Please provide the full form for CGTMSE, a scheme meant for

Micro and Small Enterprises

Options:-

▪Credit Guarantee Trust for Micro and Small Enterprises, Option ID :- 2225,

▪ Credit Guarantee Fund Trust for Micro and Small Enterprises, Option ID :- 2226,

▪ Credit Guarantee Fund towards Micro and Small Enterprises, Option ID :- 2227,

▪ Collateral Guarantee Trust for Micro and Small Enterprises, Option ID :- 2228,

Answer Given:- Credit Guarantee Trust for Micro and Small Enterprises, Option ID : -2225

Question ID:- 567

Given below are two statements:

Statement I : Ideas should not be examined for their real-life use and application.

Statement II : Business opportunity can be described as an economic idea that can be implemented to create business enterprises and earn profits.

In light of the above statements, choose the correct answer from the options given below

Options:-

▪Both Statement I and Statement II are true, Option ID :- 2265,

▪ Both Statement I and Statement II are false, Option ID :- 2266,

▪ Statement I is true but Statement II is false, Option ID :- 2267,

▪ Statement I is false but Statement II is true, Option ID :- 2268,

Answer Given:- Statement I is false but Statement II is true, Option ID : -2268

Question ID:- 568

Match List I with List II.

List I	List II
(A) Raymond	(i) A gift for someone you love
(B) Weekender	(ii) The complete man
(C) Amul	(iii) I`m loving it
(D) McDonald	(iv) Wear your attitude

Choose the correct answer from the options given below:

Options:-

- **(A)-(i), (B)-(iv), (C)-(iii), (D)-(ii) , Option ID :- 2269,**
- **(A)-(iii), (B)-(i), (C)-(iv), (D)-(ii) , Option ID :- 2270,**
- **(A)-(ii), (B)-(i), (C)-(iv), (D)-(iii) , Option ID :- 2271,**
- **(A)-(ii), (B)-(iv), (C)-(i), (D)-(iii) , Option ID :- 2272,**

Answer Given:- (A)-(ii), (B)-(iv), (C)-(i), (D)-(iii) , Option ID :-2272

Question ID:- 561

ATAL Innovation Mission aims to create and promote culture of:

Options:-

- **Innovation & energy conservation, Option ID :- 2241,**
- **Innovation & Entrepreneurship, Option ID :- 2242,**
- **Entrepreneurship & energy conservation, Option ID :- 2243,**
- **Strategy and Entrepreneurship, Option ID :- 2244,**

Answer Given:- Innovation & Entrepreneurship, Option ID :-2242

Question ID:- 560

Match List I with List II.

List I	List II
(A) OYO Rooms	(i) Vineeta Singh
(B) Sugar Cosmetics	(ii) Warren Buffet
(C) Berkshire Hathaway	(iii) Peeyush Bansal
(D) Lenskart	(iv) Ritesh Agarwal

Choose the correct answer from the options given below:

Options:-

- **(A)-(ii), (B)-(iii), (C)-(iv), (D)-(i) , Option ID :- 2237,**
- **(A)-(iv), (B)-(ii), (C)-(i), (D)-(iii) , Option ID :- 2238,**
- **(A)-(iv), (B)-(i), (C)-(ii), (D)-(iii) , Option ID :- 2239,**
- **(A)-(i), (B)-(ii), (C)-(iii), (D)-(iv) , Option ID :- 2240,**

Answer Given:- (A)-(iv), (B)-(i), (C)-(ii), (D)-(iii) , Option ID :-2239

Question ID:- 563

The five phases of the entrepreneurial process are:

Options:-

- **Opportunity evaluation, planning, idea generation, growth, company formation/launch , Option ID :- 2249,**

- Idea generation, growth, opportunity evaluation, planning, company formation/launch , Option ID :- 2250,
- Idea generation, growth, company formation/launch, opportunity evaluation,planning , Option ID :- 2251,
- Idea generation, opportunity evaluation, planning, company formation/launch, growth , Option ID :- 2252,

Answer Given:- Idea generation, opportunity evaluation, planning, company formation/launch, growth , Option ID : -2252

Question ID:- 564

Founders translate company ideas into business model hypotheses, test assumptions about customers' needs, and then create a _____to try out their proposed solution on customers.

Options:-

- Beta version, Option ID :- 2253,
- Brand, Option ID :- 2254,
- Minimum viable product, Option ID :- 2255,
- Service, Option ID :- 2256,

Answer Given:- Minimum viable product, Option ID : -2255

Question ID:- 558

Document that projects the income, expenses, and profits of a business over a multi-year period

Options:-

- Technical Plan, Option ID :- 2229,
- Marketing Plan, Option ID :- 2230,
- Financial Plan, Option ID :- 2231,
- Management Plan, Option ID :- 2232,

Answer Given:- Financial Plan, Option ID : -2231

Question ID:- 549

Please select the most appropriate reason for the government's increasing role in business globally

Options:-

- Costs of production have continued to increase, Option ID :- 2193,
- People's attitudes have changed, Option ID :- 2194,
- Products have become very technical, Option ID :- 2195,
- Competition in the marketplace has changed, Option ID :- 2196,

Answer Given:- People's attitudes have changed, Option ID : -2194

Question ID:- 552
According to Schumpeter, which of the following is the primary function of a new age entrepreneur
Options:-

- Creativity, Option ID :- 2205,
- Innovation, Option ID :- 2206,
- Invention, Option ID :- 2207,
- Skill, Option ID :- 2208,

Answer Given:- Innovation, Option ID : -2206

Question ID:- 554
Which one of the following factors is not relevant for judging the adequacy of market?
Options:-

- Total Present Domestic Market, Option ID :- 2213,
- Competitors and their market shares, Option ID :- 2214,
- Export Market, Option ID :- 2215,
- Labour Market, Option ID :- 2216,

Answer Given:- Labour Market, Option ID : -2216

Question ID:- 565
Sequoia capital is a/an:
Options:-

- Angel investor, Option ID :- 2257,
- Venture capital firm, Option ID :- 2258,

- Fintech Start-up, Option ID :- 2259,
- None of the above, Option ID :- 2260,

Answer Given:- None of the above, Option ID : -2260

Question ID:- 562

'Shishu', 'Kishore' and 'Tarun' are the three products created by _____ to signify the stage of growth/development and funding needs of the beneficiary micro unit/entrepreneur and also provide a reference point for the next phase of graduation/growth.

Options:-

- MUDRA Yojana, Option ID :- 2245,
- Jan Dhan Yojana, Option ID :- 2246,
- Ayushman Bharat Yojana, Option ID :- 2247,
- None of the above, Option ID :- 2248,

Answer Given:- MUDRA Yojana, Option ID : -2245

Question ID:- 553

Shruti wants to start a small floral shop. As a part of her business plan, he prepared an "entertaining MS PowerPoint Presentation" to garner interest among potential investors and trigger discussion. This format of business plan is known as

Options:-

- Business Talk , Option ID :- 2209,
- Business Plan , Option ID :- 2210,
- Pitch deck , Option ID :- 2211,
- Presentation , Option ID :- 2212,

Answer Given:- Pitch deck , Option ID : -2211

Question ID:- 556

Having more than one customer segment:

Options:-

▪Can never be beneficial as this makes an entrepreneur lose focus , Option ID :- 2221,

▪ Can never be beneficial as it brings in undesired complexity , Option ID :- 2222,

▪ Can be beneficial as it helps maintain consistent business throughout the year , Option ID :- 2223,

▪ Can be beneficial as it helps reduce costs , Option ID :- 2224,

Answer Given:- Can be beneficial as it helps maintain consistent business throughout the year , Option ID : -2223

Question ID:- 550

Match List I with List II.

List I (Profession)	List II (Task-Outcome)
(A) Entrepreneur	(i) Utility Maximization
(B) Manager	(ii) Get the work done
(C) Retailer	(iii) Calculated Risk taking
(D) Customer	(iv) Value Addition

Choose the correct answer from the options given below:

Options:-

▪(A)-(iii), (B)-(ii), (C)-(iv), (D)-(i) , Option ID :- 2197,

▪ (A)-(ii), (B)-(iii), (C)-(iv), (D)-(i) , Option ID :- 2198,

- (A)-(iv), (B)-(ii), (C)-(i), (D)-(iii) , Option ID :- 2199,
- (A)-(iii), (B)-(ii), (C)-(i), (D)-(iv) , Option ID :- 2200,

Answer Given:- (A)-(iii), (B)-(ii), (C)-(iv), (D)-(i) , Option ID : -2197

Question ID:- 555

An entrepreneur can get a lot of quality information about competitors from_____.

Options:-

- Company reports and published accounts , Option ID :- 2217,
- Product information leaflets , Option ID :- 2218,
- Websites , Option ID :- 2219,
- All the above , Option ID :- 2220,

Answer Given:- All the above , Option ID : -2220

Question ID:- 559

Which of the following terms appropriately refers to the attractive idea that an entrepreneur invests in?

Options:-

- Opportunity, Option ID :- 2233,
- Possibility, Option ID :- 2234,
- Business, Option ID :- 2235,
- Notion, Option ID :- 2236,

Answer Given:- Opportunity, Option ID : -2233

Question ID:- 551

A professional or manager who takes a new initiative for his/her organisation and establish a new distinct business unit for the same organisation can appropriately be referred as:

Options:-

- Business Leader, Option ID :- 2201,
- Industrialist, Option ID :- 2202,

- Entrepreneur, Option ID :- 2203,
- Intrapreneur, Option ID :- 2204,

Answer Given:- Intrapreneur, Option ID : -2204

Question ID:- 566
Given below are two statements:
Statement I : 'Diversification' means adding new lines of business.
Statement II : Differentiation means creating specialized products that gain competitive advantage with a particular segment of the market.
In light of the above statements, choose the correct answer from the options given below

Options:-

- Both Statement I and Statement II are true, Option ID :- 2261,
- Both Statement I and Statement II are false, Option ID :- 2262,
- Statement I is true but Statement II is false, Option ID :- 2263,
- Statement I is false but Statement II is true, Option ID :- 2264,

Answer Given:- Both Statement I and Statement II are true, Option ID : -2261

BYJU'S EXAM PREP

PREPARE FOR **CAT**

NMAT, IIFT, XAT, CMAT, Mah-CET, SNAP, TISSNET & More

Hello Aspirant,

Did you know that clearing **MBA Exams** with good scores makes you eligible for **Top Business Schools** in India? It helps you get reputed jobs as a **successful manager** and enjoy the benefits of a secure future.

At **BYJU'S Exam Prep** we understand the importance of your career goals. So, to ensure that you are moving in the right direction for your **perfect exam preparation**, we offer you an **Online Classroom Program** where you will get **comprehensive preparation** for all your exams.

So why wait? Join **BYJU'S Exam Prep today** and get closer to your dream job.

Know More

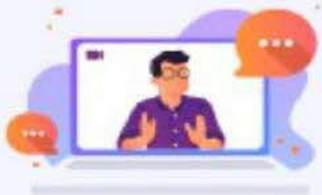

Online Classroom Program Offerings

- Live Classes by Top Faculty
- Enhanced Preparation with Daily Study Plans for Consistent Learning
- Comprehensive Study Material designed by Subject Experts
- Unlimited Latest Pattern Test Series
- 100% Doubt Resolution by Experienced Faculty
- Report Card with In-depth Analysis of Current Performance Level

Prepare With Our Expert Faculty

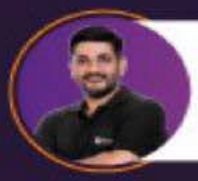

SARAL NASHIER
Quant & DILR Expert
99.9%ile in CAT
Exp.: 16+ Years

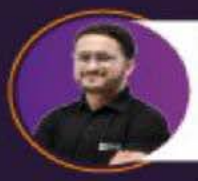

PRANAV PANT
Quant & DILR Expert
99.9+%ile in CAT
100%ile DI-LR CAT 2016

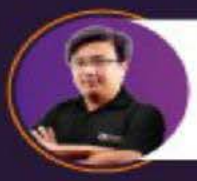

SANOUJAM DASOBANTA
English Expert
99.9+%ile VARC, CAT
Exp.: 17+ Years

and many more...

Our Achievers

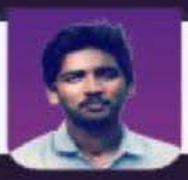

99.92%ile CAT
Bharath Reddy

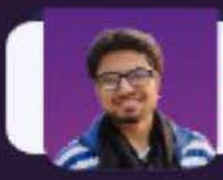

99.90%ile CAT
Shreyansh Sinha

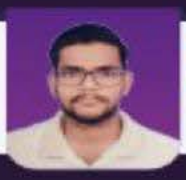

99.10%ile CAT
Lalit Singhal