gradeup

SSC CHSL Tier I Exam Analysis
13th October 2020
Questions asked in All Shifts

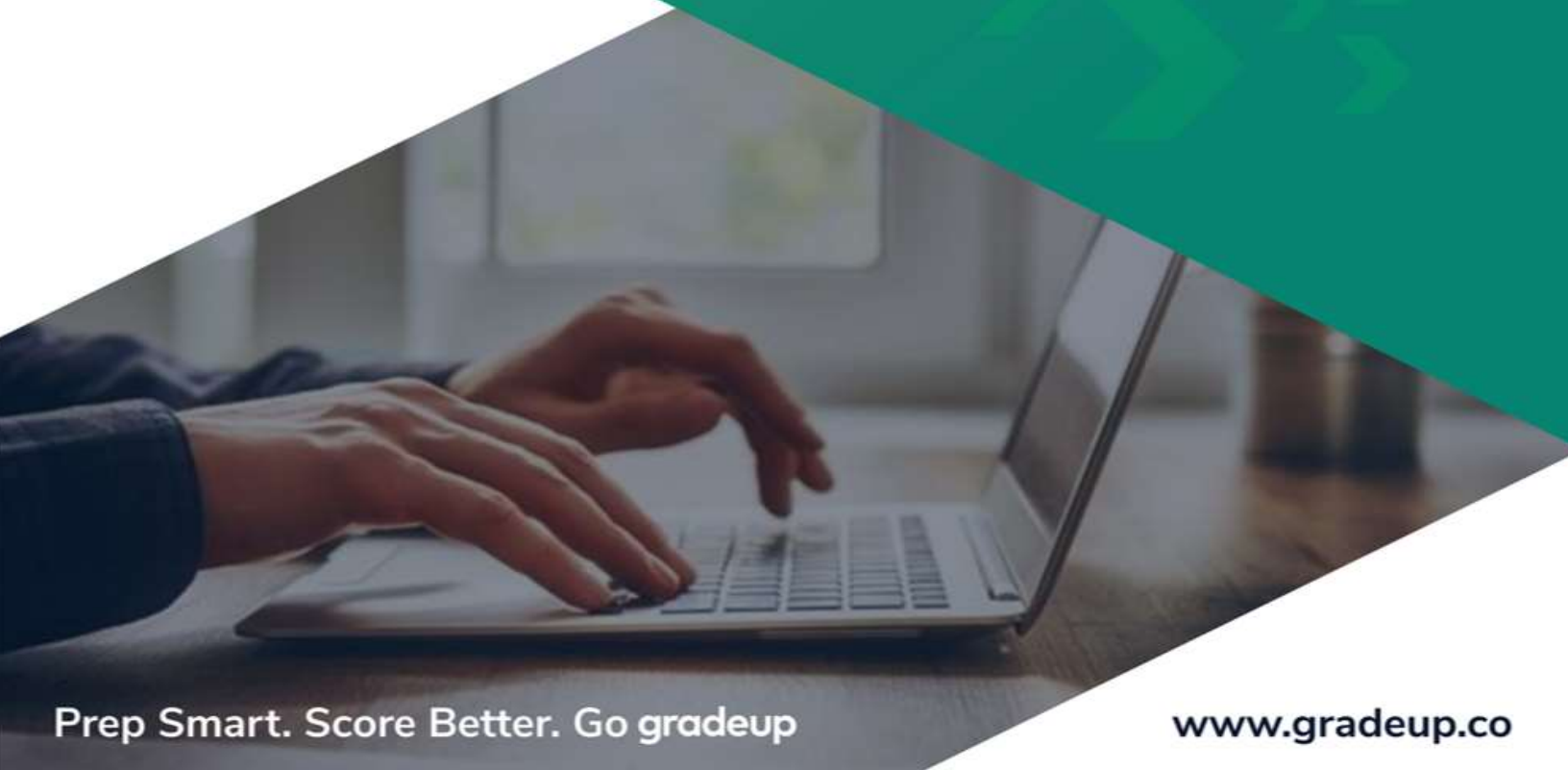

Prep Smart. Score Better. Go gradeup

www.gradeup.co

Questions Asked in the General Awareness Section

- CAG is appointed by whom? President
- Who is the new chairman of TRAI? PD Vaghela
- Who abolished sati pratha and in which year? Lord William Bentinck in 1829
- How many parathyroid glands are present in the human body ? 4
- Who won the Rabindranath Tagore literary prize 2019 ? Rana Das gupta
- Which chola king assumed the title of gangaikonda chola?Rajendra Chola I
- n Which currency note behind mangalyan picture printed? 2000
- **अपनी पहली सफलता के बाद आराम मत करो क्योकि अगर आप दूसरी बार में असफल हो गए**

  who said this? A. P. J. Abdul Kalam
- Who is the emerging player of IPL 2019? Shubman Gill
- What is the lifespan of RBC? 100 - 120 Days
- Sattariya dance is related to which state?Assam
- Garo khasi and jaintia hills are in which state of india? Meghalaya
- Who was the most valuable player in ipl 2019?Andre Russell
- Which is the highest waterfall in india? Kunchikal Falls (Karnataka)
- Article 40 is related to _____. Panchayati Raj
- Who appoints CAG of India? President
- Who got the Dronacharya Award in Kabaddi in 2019? Rambir Singh Khokar
- indradhanush-2 started in how many districts of UP? 35
- who is the first indian to win wimbledon junior singles title? Ramanathan Krishnan
- Who is new PM of RUSSIA? Mikhail Mishustin
- Which Indian author book is selected for 2020 Booker prize?Avni Doshi
- Which of the following is the natural satellite of Mars? Phobos & Deimos
- Who won the US open men's single 2019 ? Rafael Nadal
- MAYURBHANJ CHHAU Dance belong to which state of India?OdishaCAG
- Citizen Delhi: My Times, My Life written by whom? Sheila Dikshit
- oil of vitriol chemical name?Sulfuric acid
- Who is LaLiga's Brand Ambassador in India? Rohit Sharma
- Name the metal that can be easily cut with a knife? Sodium
- Which language is used in Mughal court? Persian
- Who is CM of chhattisgarh? Bhupesh Baghel
- "Poorna Swaraj demanded on which day? **January 26, 1930**
- Who is CEO OF the World Bank? Mari Pangestu
- Rajiv Gandhi Khel ratna award was started in the year?
- Modern periodic table is arranged according to ? Atomic number
- Article 49 of Indian constitution is related to? Protection of monuments and places and objects of national importance
- Which country will host BRICS 2021 ? India

SSC CGL & CHSL 2020 Course | Most comprehensive study plan for CGL & CHSL Tier 1 Exams | START FREE TRIAL

Questions Asked in the Quantitative Aptitude Section

- Which one is the larger of the following: 3400 or 4300?
- A shopkeeper incurs a loss of 10% on selling an article at Rs 2436. At what price should he sell the article to earn a profit of 30%.
- A six-digit number 59A44B is completely divisible by 36. Find the maximum value of A+B.
- **In a class, 35% students passed in Mathematics, 47% students passed in History and 15% students passed in both the subjects. Then, find the percentage of students failed in only one subject. एक क्लास मै 35% छात्र गणित में तथा 47% छात्र इतिहास में पास होते तथा 15 % छात्र दोनों में पास होते है I तो केवल एक विषय में फैल होने कुल कितने % छात्र है**
- If cosA, SinA and cotA are in G.P. Then, $\tan^6 A - \tan^2 A$.
- In a circle with centre 'O' and radius $2\sqrt{2}$ cm. AB is the chord of the circle and C is a point lies on the minor arc such that ∠ACB = 135°. Then find the length of AB.
- If $(1 + \sin\theta - \cos\theta)/(1 + \sin\theta + \cos\theta) + (1 + \sin\theta + \cos\theta)/(1 + \sin\theta - \cos\theta) = 4$ then find θ.
- If $a + b = 8$ and $a + b + a^2b + ab^2 = 128$ then find $a^3 + b^3$.
- The ratio of amount distributed between A & B is 4:7 and the ratio of amount
- distributed among B & C is 4:7. The total amount distributed among three is 279, then the part of B is:
- A triangle has sides as 34, 25, 39 cm. A square has area 21 unit^2 more the the area of this triangle. Then find the side of the triangle.
- If $x^4 + 1/x^4 = 257/16$. Find $(8/13)(x^3 + 1/x^3)$
- B takes 45% more time than A to complete a work. A & B work together for 58 days. Remaining work was done by B in 29 days. In how many days A would complete the whole work?
- A mixture contains 80% acid and rest water. The part of the mixture that should be removed and replaced by the same amount of water to make the new ratio of acid and water 4:3.
- 7 men and 5 women can complete a work in 34 days while 5 men and 8 women can complete the same work in 28 days. So in how many days 3 men and 5 women can complete the same work?
- If $x - y = 4$ and $xy = 45$, then find the value of $x^2 + y^2$ = ?
- If A:B:C = 7:8:9 and sum of A, B, and C is 504 then find part of B?
- Simplify the following: (37 of 4151825) of (28916(34+24)2)
- In a ▲ ABC, ∠A = 34°. If the external Angle bisector of ∠C and Internal Angle Bisector of ∠B meet at some point P. Find ∠BCP?
- A sold an article to B at 20% profit and B sold it to C at 10% profit for Rs. 132000. If C had bought it directly from A, he would have paid 5% less than what he paid to B. Find the profit of A?

SSC CGL & CHSL 2020 Course | Most comprehensive study plan for CGL & CHSL Tier 1 Exams | START FREE TRIAL

- The distance between two railway stations is 1176 km. The express train takes 5 hrs less than the passenger train, also the speed of the passenger train is 70 m/hr less than the express train. Then find the time taken by passenger train to reach the destination?
- Solve: secA(1 - sinA)(secA + tanA)
- 50% of (P - Q) = 30% of (P + Q). If Q is x% of P then find the value of x.
- A man borrowed Rs.12,000 at simple interest for some rate of interest. After 4 months he again borrowed Rs.6000 at double rate of interest.If he paid Rs.2400 as total interest. Then find the rate of interest.
- Solve: $1/\sqrt{(9 - 4\sqrt{5})} + 1/\sqrt{(9 + 4\sqrt{5})}$
- The average of 35 consecutive numbers is N. On dropping first ten numbers and adding the next 10 consecutive numbers the average becomes M. If $M^2 - N^2 = 600$. Then find the average of 3M and 5N.
- If 50% of (p-q) = 30% of (p+q), then find p:q?
- If M.P. = Rs.3600, C.P. = Rs.2800 and discount of 10% is offered on the sale of the article. Then find the profit percentage.
- If tan(2θ + 45°) = cot(3θ - 15°) then find θ.
- **If** tan(2x + 45°) = cot(3x - 15°), find x.
- If Rs. 5000 are lent at 4%, 3%, and 2% rate of interest per annum at compound interest. Find the Amount after 3 years.
- The cost price of an article is Rs. 2800 and Marked price is Rs.3600. If a discount of 16% is offered on the sale of the article. Then the Profit percentage will be:
- If the marked price of an article is Rs 850 and selling price is Rs 748, then find the discount percentage.
- If the lengths of sides of a cuboid are 8 cm, 9 cm and 10 cm then find the volume of the cuboid.
- If a:b = 3:5 and b:c = 2:3, then find a:b:c.

Questions Asked in the General Intelligence & Reasoning Section

- NAGALAND : Kohima :: ASSAM : _____Ans. Dispur
- Find the related number: 29 : 481 :: 57 : ?
- If 29 jan 2003 is wednesday what day is on 26 feb 2005?
- Logical Ven Diagram - Women, Nurse, Mother
- Number series - 7, 8, 10, ?, 17
- One question on coded Blood Relation
- Weight : Kilogram:: Resistance : ?
- Coding - Reverse coding
- Letter series - +6, +6…….
- Logical Ven Diagram - Doctor, Female, neurosurgeon

SSC CGL & CHSL 2020 Course | Most comprehensive study plan for CGL & CHSL Tier 1 Exams | START FREE TRIAL

- Logical Arrangement: City,Village,Country,State
- One question on the Prime number series was asked.
- Syllogism asked 2statements/ 4 conclusion
  Statements:
  Some trees are bushes.
  Some bushes are river,
  No river is tree.
  (Conclusion & options not remembered)
- Fillers question present having repeated pattern aabbcc/ aabbcc…..like that
- Mirror image question - Square box having face figure

Questions Asked in the English Section

- Cloze Test - Hampi Caves
- Voice - Conversion of Present tense(in active voice) to past tense (in passive voice)
- Idiom - fit as fiddle Ans. In excellent form or health
- Spelling Error - lacquer
- Spelling Error - intention
- Syn - constraint Ans. inhibition, refrainment, repression
- Antonym - disclose Ans. conceal
- Spotting Error on conditional sentence was there and you need to make 'will' to 'would'.
- Antonym - Altruistic
- Sentence improvement - "---------- _since 15 years__" was given; it should be 'for'.
- **Antonym - Opulent (धनी, दौलतमन्द) Meaning: having a large estate or property Ans. Destitute**
- **Syno/anto - Sparse (कम घना) Synonym: scanty Antonym. copious, generous.**
- **Synonym/antonym - malignant (घातक, हानिकारक) Ans. Synonym : Despiteful, Hateful; Antonym: benignant, loving**
- **Syn/Ant - Enrage (क्रुद्ध करना) Ans. Synonyms: anger, incense ; Antonyms: delight, gratify, please**
- **Anto/Syno : Diverse: differing from one another (विविध), विभिन्न Synonym: different; Antonym: same, similar**
- Cloze Test - Technology Vs environment

SSC CGL & CHSL 2020 Course | Most comprehensive study plan for CGL & CHSL Tier 1 Exams | START FREE TRIAL

- Narration - on conversion have to past to past perfect tense. (He asked ritu, "_____".

- Spelling error - Accommodate
- Spelling error - Business
- Error Spotting - Scientist has / scientists have (either was right)
- Error Spotting - The mother and his three children was (correct should be 'were') ____doing something_____.
- Idiom - BITE OFF MORE THAN YOU CAN CHEW Ans. take on a commitment one cannot fulfil.
- **One word Substitution - Marked by extreme or excessive care in the consideration or treatment of details. Ans. Meticulous (नुकताचीन, सूक्ष्म)**
- **Syn - rind (पपड़ी, चमड़ा) Ans. Skin**
- **Antonym - nebulous (अस्पष्ट) Ans. accessible, clear**
- Antonym - Instant
- Idiom - gut feeling
- Cloze test - it was based on the architecture of fatehpur sikri.
- Voice - He bought _____(something)_____.
- Narration - She said, "What a beautiful painting?"
- Spelling error - supporter
- Spotting Error - Most of {(the) wasn't given in the sentence but should be added} voters have elected _____.
- Idiom - take to heart
- One word substitution - masochist

***

SSC CGL & CHSL 2020 Course | Most comprehensive study plan for CGL & CHSL Tier 1 Exams START FREE TRIAL

gradeup SUPER

SSC CGL & CHSL 2020 Course

Most comprehensive study plan for CGL & CHSL Tier 1 Exams

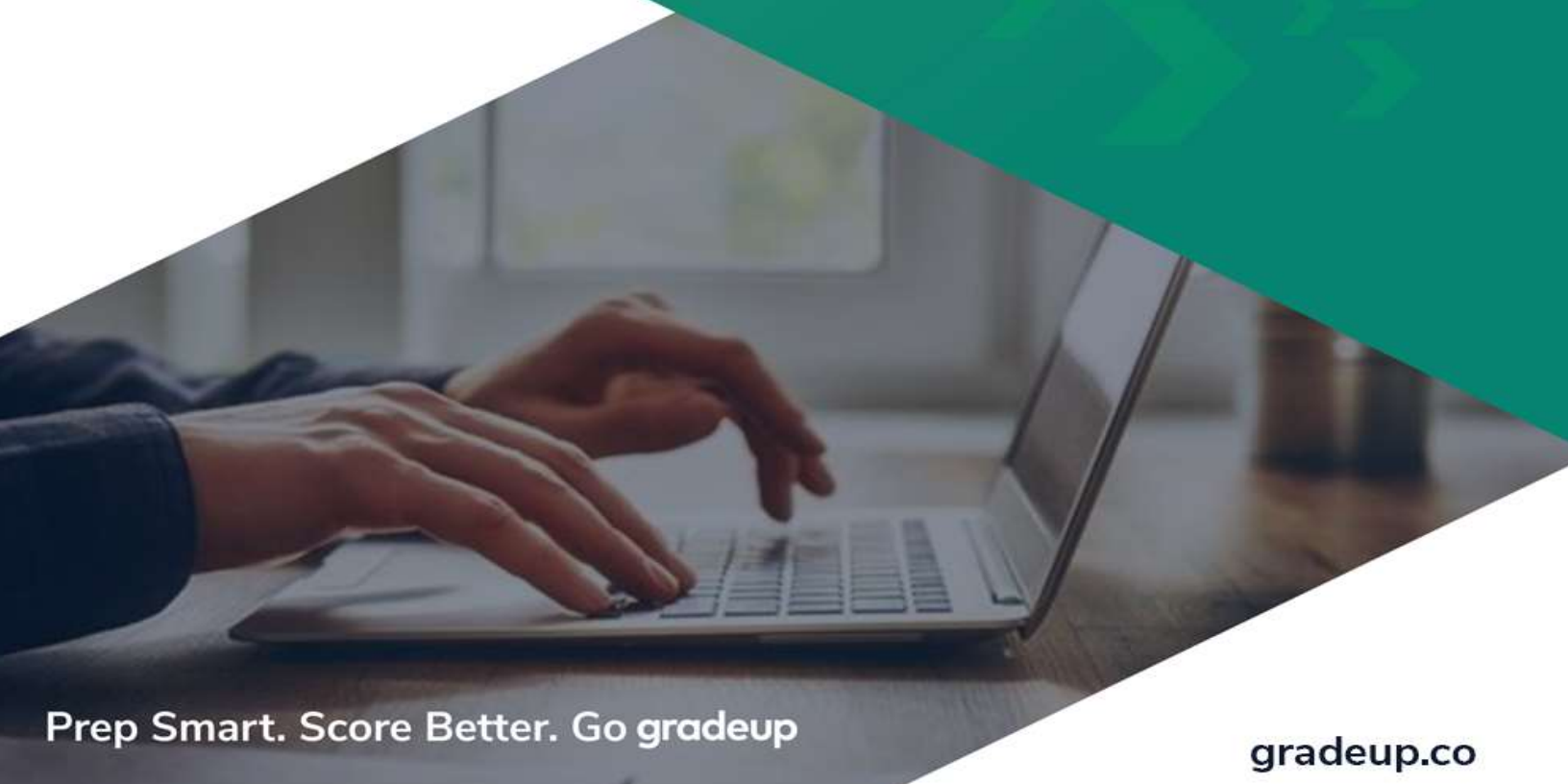

Prep Smart. Score Better. Go gradeup

gradeup.co