भाग - I/PART – I

Directions (1 – 2): Choose the word from the given options which best expresses the meaning of the underlined word.

1. Solicit
   A. Require B. Beseech
   C. Demand D. Claim
2. Amicable
   A. Friendly B. Interesting
   C. Loving D. Affectionate

Directions (3 – 4): Choose the correct alternative to complete each of the sentences given below.

3. Work hard lest you _____ fail.
   A. should not B. may
   C. may not D. should
4. _____ my brother come, give him this message.
   A. Will B. Would
   C. Ought D. Should

Directions (5 – 6): Out of the given alternatives choose the word which most closely fits each definition.

5. An old unmarried woman
   A. Spinster B. Virgin
   C. Chaperson D. Maid
6. Medicine used against a poison.
   A. Antiseptic B. Antimony
   C. Antipode D. Antidote

Directions (7 - 8): In each group of words given below, one word is spelt wrongly. Choose the word.

7. A. Across B. Adherence
   C. Arbitrage D. Accidentally
8. A. Villain B. Forcast
   C. Forego D. Omission

Directions (9 – 10): Each of the following idioms is followed by four meanings of which one is correct. Choose the correct one.

9. To look down upon.
   A. to scorn at
   B. to look at something from a height
   C. to search for something
   D. to examine superficially
10. To pull strings
   A. to act as a mediator
   B. to tighten up
   C. to become alert
   D. to manipulate

Directions (11 – 13): Each of the following sentences has been divided into four parts : (1), (2), (3) and (4). There is an error in one of the parts. Identify the part which has the error.

11. You must go (1) / to my village (2) / and see my property (3) / before you returned (4).
12. There is going (1) / to be a election (2) / of office-bearers (3) / of the cooperative society (4).
13. Just (1) / three minutes before (2) / the train was to reach Pantra (3) / she suddenly screeched to a halt (4).

Directions (14 - 15): In each of the following items, choose the word opposite in meaning to the given word.

14. Discount
   A. Concession B. Interest
   C. Premium D. Profit
15. Enough
   A. Less B. Inadequate
   C. Scarce D. Deficit
16. उच्चारण स्थान के आधार पर हिन्दी-व्यंजनों को कितने वर्गों में रखा जाता है? निम्नलिखित में से सही विकल्प को चिह्नित कीजिए :
   A. ग्यारह B. नौ
   C. सात D. पांच
17. 'को' किस कारक की विभक्ति है? निम्नलिखित में से सही विकल्प का चयन कीजिए :
   A. आपादन B. कर्ता
   C. कर्म D. संबंध

18. 'पानी में आग लगाना' - मुहावरे के अर्थ का दिए गए विकल्पों में से चयन कीजिए :

A. असंभव कार्य को संभव कर डालना

B. शांति में विध्न डालना

C. क्षुब्ध होना

D. पुरानी दुश्मनी को ताजा करना

19. 'दोपहर के बाद का समय' - के लिए निम्नलिखित शब्दों में से कौन-सा उपयुक्त है? चिह्नित कीजिए :

A. सन्ध्या B. अपराह्न

C. पूर्वाह D. दिन

20. 'आविर्भाव' का विपरीतार्थक शब्द निम्नलिखित विकल्पों में से छांटिए :

A. सुप्त B. तिरोभाव

C. समभाव D. अन्तर्धान

21. 'शिव की आराधना करनेवाले' को क्या कहते हैं? निम्नलिखित विकल्पों में से सही विकल्प को चिह्नित कीजिए :

A. सिद्ध B. शाक्त

C. शैव D. वैष्णव

22. 'यशोधरा' शब्द का सन्धि-विच्छेद निम्नलिखित विकल्पों में से एक है | सही विकल्प को चिह्नित कीजिए :

A. यश: + धरा B. यश + उधरा

C. यशो + धरा D. यश + अधरा

23. सही विकल्प को चुनकर निम्नलिखित वाक्य के रिक्त स्थान की पूर्ति कीजिए :

सिंहासन खाली करो कि _____ आती है |

A. असुर B. जनता

C. लोक D. देवता

24. 'कौन' सर्वनाम का गुणवाचक शब्द दिए गए विकल्पों में से चिह्नित कीजिए :

A. कैसा B. कितना

C. किस D. कितने

25. पद-क्रम की द्रष्टि से निम्नलिखित विकल्पों में से कौन-सा असंगत है?

A. आशा - निराशा B. स्वर्ग - नरक

C. सार्थक - निरर्थक D. विराग - राग

26. निम्नलिखित वाक्यों में से अशुद्ध वाक्य का चयन कीजिए :

A. हेमा मुझसे प्यार करती है |

B. गीता अच्छी पुस्तक है |

C. संजय देखने में सुन्दर लगता है |

D. मैंने आपके लिए शहर के अच्छी होटल से खाना मँगवाया है |

27. 'अतीव' शब्द में निम्नलिखित में से कौन-सा उपसर्ग है?

A. अपि B. अधि

C. अति D. अती

28. हिंदी में शब्दों का लिंग-निर्धारण किसके आधार पर होता है? निम्नलिखित विकल्पों में से सही विकल्प को चिह्नित कीजिए :

A. विशेषण B. क्रिया

C. सर्वनाम D. संज्ञा

29. निम्नलिखित शब्दों में से शुद्ध वर्तनी उज्जवलवाले शब्द का चयन कीजिए :

A. उजज्वल B. उज्जवल

C. उज्वल D. उज्ज्वल

30. 'डॉक्टर ने मरीज को देखा और उसे दवा दी |'

A. संयुक्त - मिश्र वाक्य

B. सरल वाक्य

C. मिश्र वाक्य

D. संयुक्त वाक्य

PART – II

31. The Reserve Bank of India has directed all the bank to make _____ cards mandatory for all transactions w.e.f. January 01, 2017.
    A. ATM B. Voter ID
    C. Adhaar D. Credit
32. Union Cabinet on Aug 31, 2016 gave its approval to the radical changes in the FDI regime by allowing increase upto 100% in :
    A. Farms and farm products
    B. Defence Sector
    C. Telecommunication industry
    D. Indian education system
33. The new Director of Press Trust of India with effect from Sept. 2016, is :
    A. Riyad Matthew
    B. Shyam Benegal
    C. Hormusji N. Cama
    D. Prannoy Roy
34. The Harvard Foundation's 2015 Humanitarian of the Year Award has been given to _____.
    A. Kailash Satyarthi
    B. Baba Amte
    C. Malala Yousufzai
    D. Bill and Melinda Gates
35. Who won the (Filmfare) best actress award for the year 2015?
    A. Sonakshi Sinha
    B. Kareena Kapoor
    C. Deepika Padukone
    D. Bhumi Padnekar
36. The International Court of The Hague in July 2016 rejected China's claim over :
    A. Yellow Sea
    B. East China Sea
    C. Taiwan Starits
    D. South China Sea
37. India's multitask supersonic fighter plane was named "Tajas" by :
    A. Air marshal Jasbir Wali
    B. Narendra Modi
    C. Abdul Kalam
    D. Atal Bihari Bajpai
38. As per data released by the central statistics office. India's projected GDP growth in Q1 of 2016-17 is :
    A. 7.9% B. 7%
    C. 7.1% D. 7.2%
39. India's oldest aircraft carrier recently decommissioned was :
    A. INS Konkan B. INS Virrat
    C. INS Vikrant D. INS Arihant
40. Which of the following states is NOT going to have elections to the state assembly in 2017?
    A. Uttarakhand B. Uttar Pradesh
    C. Rajasthan D. Punjab
41. Name the Indian gymnast who narrowly missed a bronze medal :
    A. Diana kunju
    B. Deepika Kumar
    C. Deepti Karmarkar
    D. Dipa Karmakar
42. From 21st September 2016 onwards, the official residence of our Prime Minister will be called :
    A. Pradhan Mantri Nilayam
    B. 7, RCR
    C. Lok Kalyan Niwas
    D. Panchwati
43. The newly drafted Surrogacy (Regulation) Bill permits surrogacy for the parents :
    I. who have been married for five years and can't have children naturally.
    II. who lack access to other reproductive technologies.
    A. Both (I) and (II) are false.
    B. (a) is true and (b) is false.
    C. (II) is true and (I) is false.
    D. Both (I) and (II) are true.
44. International peace day was celebrated all over the world on :
    A. September 16,2016
    B. September 19,2016
    C. September 21,2016
    D. September 28,2016
45. First rank in Sustainable Development Index (SDI) 2016 was given to :
    A. U.K. B. Finland
    C. Norway D. Sweden
46. Irom Sharmila has recently formed a new political party called :
    A. People's Resurgence and Justice Alliance
    B. People's political Alliance
    C. People's Justice Alliance
    D. Resurgence and Justice Alliances of people

47. UNESCO Confucius Prize – 2016 has been awarded to :
A. Jan Shikshan Sansthan, Mallapuram
B. Saksharata Niketan, Lucknow
C. National Institute of Open Schooling Delhi
D. Step-by-step, Nagor

48. Expressing its opinion on the defamation Law, the Supreme Court has said :
A. Political leaders should be careful about their speech and expression.
B. Freedom of speech and expression is not an absolute right.
C. Right to reputation supersedes the right to freedom of speech.
D. Freedom of speech has no constitutional validity.

49. Fiwrst Indian woman cricketer to be honoured with MCC life membership is :
A. Neetu David
B. Anjum Chopra
C. Jhulan Goswami
D. Mithali Raj

50. How many candidates of Indian origin won election (2016) to Canada's House of Commons ?
A. 19 B. 12
C. 15 D. 17

51. Scramjet Rocket Engine was successfully test fired recently by :
A. ICSR B. ISRO
C. DRDO D. BARC

52. Which one is odd-man-out ?
A. World Food Day – Oct, 01
B. World Polio Day _ Oct, 24
C. World Teacher's Day – Oct, 05
D. World Mental Health Day – Oct, 10

53. In July 2016_____ was appointed the new Chairman of Airports Authority of India.
A. Ashok Prasad
B. A.K. Patnaik
C. Guruprasad Mohapatra
D. A.B. Pandey

54. The Supreme Court has reprimanded BCCI and given it an ultimation to :
A. dissociate itself from International Cricket Conference.
B. release funds for upcoming test series
C. appoint a subpanel to review Lodha panel's recommendations
D. implement Lodha panel's recommendations

55. Who was the captain of Indian Women's hockey team for Rio Olympics ?
A. Deepika B. Rani Rampal
C. Sushila Chanu D. Poonam Rani

56. Donald Trump is the _____ President of the USA.
A. 47th B. 44th
C. 45th D. 46th

57. The Nobel Prize for Medicine 2016 has been awarded to :
A. Bob Dylan
B. Yoshonori Oshumi
C. David Thoules
D. Frazer Stodart

58. Match the books recently published with their authors :

A		B	
(a)	Tiger : The Life of Tipu Sultan	(i)	Neena Gopal
(b)	All of us in our own life	(ii)	Manjushree Thapa
(c)	The Assassination of Rajiv Gandhi	(iii)	Kate Brittle Bank

	(a)	(b)	(c)
A.	(iii)	(i)	(ii)
B.	(iii)	(ii)	(i)
C.	(i)	(ii)	(iii)
D.	(ii)	(i)	(iii)

59. Central Board of Direct Taxes launched e-nivaran facility to help the taxpayers.
It relates to :
I. Income Tax Refunds
II. Income Tax Returns
III. Tax Deducted at Source
A. All I, II and III are true.
B. I is true and II is false.
C. II is true and III is false.
D. III is true and I is false.

60. In Rio Olympics 2016, after having played for 90 minutes at what score was the football final match tied between Brazil and Germany?
A. 3 – 3 B. 0 – 0
C. 1 – 1 D. 2 – 2

61. After a meeting between President Barack Obama and Myanmar State Counsellor Aung San Suu Kyi, the US seems to be prepared :
A. to provide military support to the new government
B. to support her government against the military Junta
C. to rehabilitate the Muslim refugees
D. to lift all sanctions on Myanmar

62. Who was the chief guest on our R-Day parade 2016?
A. Sheikh of Qatar
B. Crown Prince of Abu Dhabi
C. King of UAE
D. Sheikh of Dubai

63. "Indian Banks have recently recalibrated their ATMs."
Here ATM stands for :
A. Automated Transfer Machine
B. Automatic Transfer of Money
C. Automated Transfer of Money
D. Automated Teller Machine

64. The first Indian woman to win a Gold medal in Paralympic Games 2016 is :
A. Alka Grace B. Sakshi Malik
C. Deepa Malik D. Varuna Bhati

65. Who won the (Filmfare) best actor award for year 2015?
A. Shah Rukh Khan
B. Amitabha Bachchan
C. Akshay Kumar
D. Ranveer Singh

66. 8th BRICS Summit held in October 2016 took place in _____.
A. Mumbai B. Goa
C. Ahmedabad D. Agra

67. The recent meet of BRICS Women Parliamentarians was held at :
A. Mt. Abu B. Ajmer
C. Jaipur D. Jodhpur

68. According to Forbes, 100 Richest Indians List, number one rank is held by _____.
A. Mukesh Ambani B. Nusli Wadia
C. Azim Premji D. Dilip Shanghvi

69. Nobel Peace Prize 2016 winner, July Manual Sentos is the President _____.
A. Venezuela B. Ecuador
C. Paraguay D. Colombia

70. The Delhi High Court has recently grant Indian citizenship to those Tibetans will were born here between ;
A. January 31, 1960 – March 31, 1990
B. August 15, 1947 – July 30, 1987
C. January 26, 1950 – July 01, 1987
D. January 01, 1952 – August 15, 1990

71. Which of the following has the san relationship as that of Brother : Sister?
A. Father : Daughter B. Father : Mother
C. Husband : Wife D. Father : Son

72. Take the given statements as true even if they seem to be at variance from commonly known facts and decide which of the conclusions logically follows from the statements.
Statements :
All Mangoes are fruits. Some fruits are vegetables. No vegetable is cereal.
Conclusion :
I. Some fruits are Mangoes
II. Some cereals are vegetables
III. Some fruits are cereals.
A. Only conclusion II and III follow
B. Only conclusion I follows
C. Only conclusion I and II follow
D. Only conclusion II follows

73. Konika said, 'Vivek is my Mother's only Son and Father of Jaya's only Daughter Sonal". How is Sonal related to konika?
A. Grand daughter B. Sister-in-law
C. Niece D. Sister

74. Which of the following diagram can depict the exact relation between Table, Chair and Furniture?

A. 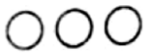
B. 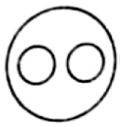
C. 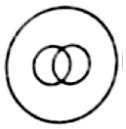
D. 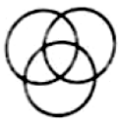

Directions (75–78): are based on the following information.

Seven persons ABCDEF and G, travelling in a bus belong to different states viz Gujarat, Assam, and Delhi. Not less than two and hot more than three persons belong to one state. Each of them wearing different colour outfit viz Red, White, Yellow, Blue, Green, Brown and Black but not necessary in same order.

E doesn't belong to Gujarat and wearing Brown colour outfit. The one who is wearing red colour belongs to Assam A belongs to Delhi as well as D too. B is wearing Yellow and belongs to same state as C and F. Nobody who belongs to state of Gujarat is wearing White or Blue. C is not wearing Green and A is not wearing Blue.

75. Who is wearing Red coloured Outfit?
A. G B. A
C. C D. D

76. Which of the following combinations of person – state – outfit colour is correct?
A. F – Gujarat – Green
B. E – Delhi – Brown
C. A – Assam – Red
D. C – Gujarat – Yellow

77. What is the colour of Outfit of D?
A. Red B. White
C. Blue D. Black

78. Which of the following combination represent the persons from Gujarat?
A. CEF B. ABC
C. BCF D. BCE

79. If the every vowel of the word 'INTERNATIONAL' is changed to its next letter in English alphabet and every consonant is changed to its previous letter in English alphabet then what should be the fifth letter from the left?
A. Q B. F
C. M D. N

80. 'Square' is related to 'Cube' in the same way as 'rectangle' is related to _____.
A. Cuboid B. Sphere
C. Cone D. Polygon

81. Which of the following alternatives has same relationship as that of JAN : JUL?
A. NOV : DEC B. MAR : SEP
C. FEB : OCT D. APR : AUG

Directions (82–83): are based on the following information.

In a group of 6 professionals, there are two couples. One of the couple is Doctor and the other is Teacher, others are Lawyer and Banker. Banker's wife is not a professional where as Lawyer is still bachelor.

82. How many male members are there in this group of 6 professionals.
A. Four B. Only Two
C. Only Three D. Three or Four

83. How many female members are there in this group of 6 professinals.
A. Three B. Only One
C. Only Two D. Two or Three

84.

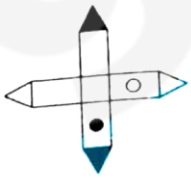

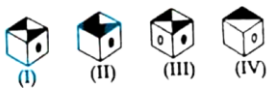

Choose the cube from alternatives that will be similar to the cube formed by folding the given figure.

A. Only (IV) B. Only (I)
C. Only (II) D. Only (III)

85. Consider the given statement to be true even if they seem to be at variance from commonly known facts, and decide which of the given conclusions logically follow(s) from the statements.

Statement :
Private school teachers are hard-working.

Conclusions :
I. Some hard-working teachers are private school teachers.
II. Government employees are not hard-working.
A. Neither conclusion I nor II follows.
B. Only conclusion I follows
C. Only conclusion II follows.
D. Both conclusion I and II follow.

86. By assuming the given statement to be true and on the basis of the information given in the statement, decide which of the suggested course(s) of action logically follows for pursuing?

Statement :
A large population of New Delhi is diagnosed by Dengue.

Course of Action :
I. The Municipal corporation should immediate carry out extensive fumigation on most affected areas of New Delhi.
II. Extensive publicity should be done on how to avoid mosquito bites and prevent out spread of disease.
A. Both Action I and II follow
B. Only Action I follows.
C. Only Action II follows
D. Either Action I or II follows

87.

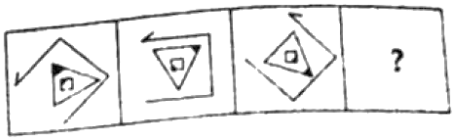

Select a figure from alternative which will continue the given series.

A. 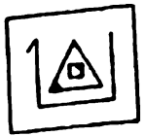
B. 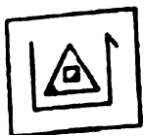
C. 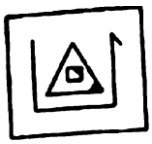
D. 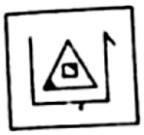

88. Kaushal is working in government organisation at good regular position. He works very honestly. He is the most liked employee in the office. He supports his sub-ordiantes and assists his seniors. He works hard but sometimes people misunderstand him. Which of the following statements is true according to the given information?
A. He is not able to express himself.
B. Kaushal is kind hearted man.
C. Kaushal is a Govt. employee.
D. He respects his seniors.

Direction (89–91) : Select a suitable figure from the four alternatives that would complete the given matrix.

89.

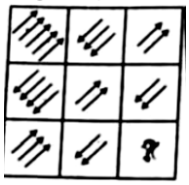

A. 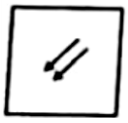
B. 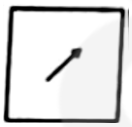
C. 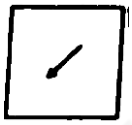
D. 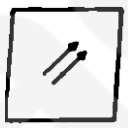

90.

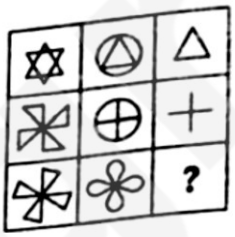

MATRIX

A. 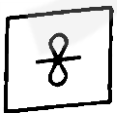
B. 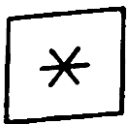
C. 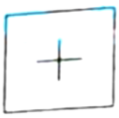
D. 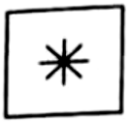

91.

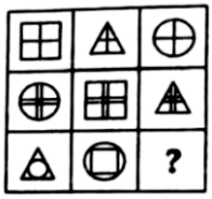

A. 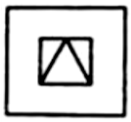
B. 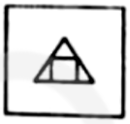
C. 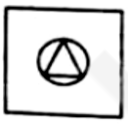
D. 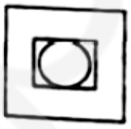

92. From the given alternatives select the word which cannot be formed by using the letters of the given word.
ENVIRONMENT
A. NEVER B. METER
C. RIVER D. ENTRE

93. Select that pair of words from the alternatives that express similar relationship as in given pair of words.
Fibre : Paper
A. Pulp : Paper B. Thread ; Needle
C. Seed : Tree D. Hair : Comb

94. Select from the alternatives that combination of numbers, which will form a meaningful word if given letters are arranged accordingly.

A	B	W	L	E	K
↓	↓	↓	↓	↓	↓
1	2	3	4	5	6

A. 314652 B. 413652
C. 251462 D. 652314

95. Salmaan is nine year old boy. He is the only child of his parents. He used to play with his friends every evening. Salmaan's father usually come home in late evening. His mother cooks tasty dinner for the family of three. Now, find the statement that must three. Now, find the statement that must be true according to the given information.
A. Salmaan plays football with his friends.
B. Salmaan's parents don't play with him.
C. Salmaan doesn't have any sibling.
D. Salmaan's mother likes cooking.

96. From the given alternatives select the word which cannot be formed by using the letters of the given word.
INTERNATIONAL
A. INNER B. RATION
C. LETTER D. TRAIN

Directions (97 – 99): are based on the following information.
A ∆ B means A is not smaller than B.
A * B means A is neither smaller than and nor equal to B.
A @ B means A is neither greater than and nor equal to B.
A + B means A is not greater than B.
A % B means A is neither greater than nor smaller than B.

97. Statements :
P @ Q, Q + R, R % T
Conclusions :
I. P @ T
II. Q + T
III. P * R
A. Only III is true
B. Only I is true.
C. Only II is true.
D. Only I and II are true.

98. **Statements :**
P * Q, Q ∆ R, R * T
Conclusions :
I. P * T
II. P ∆ R
III. Q ∆ T
A. Only II and III are true.
B. Only I is true.
C. Only II is true.
D. Only I and II are true.

99. Assuming the given statements as true decide which of the conclusions are true the basis of these statements.
Statements :
P + Q, Q % R, R @ T
Conclusions :
I. P @ T
II. Q + T
III. P + R
A. Only I and III are true.
B. Only I is true.
C. Only I and II are true.
D. Only III true.

100. Arrange the following words according to the English dictionary arrangement.
(a) peremptory (b) perceptible
(c) perceptual (d) perforation
(e) percentile
A. (e), (c), (b), (d), (a)
B. (e), (b), (c), (a), (d)
C. (e), (c), (b), (a), (d)
D. (e), (b), (c), (d), (a)

101. Choose the correct alternative which will complete the given number series.
10, 11, 15, 24, 40, 65, _____
A. 95 B. 100
C. 90 D. 101

102. Select the one which is different from other three :
A. Narmada B. Ganga
C. Yamuna D. Godavari

103. Choose the correct alternative which will complete the given letter – series.
ABCD, BDFH, CFIL, DHLP, _____
A. EJOU B. EINT
C. EJOT D. EJOS

Directions (104 – 106): are based on the following information.
Eight executives A, B, C, D, E, F, G and H are attending a meeting around the rectangular table. 'E' is sitting second to the right of 'C'. Whereas 'C' is sitting right to 'A' which is to the right of 'F'. A is sitting just opposite to 'B'. 'D' is sitting in between 'F' and 'H'. None of them are sitting on the corners. Equal number of executives are sitting on opposite sides of table. Three executives are sitting on one side of table.

104. What is the position of 'G' in respect of 'C'?
A. Just opposite
B. Immediate right
C. Immediate left
D. Second to its right

105. Who is sitting in between C and E?
A. B B. F
C. G D. H

106. Who is sitting immediate right to D?
A. H B. A
C. B D. F

107. How many such pairs of letters are there in the given word which have as many letters between them in the word as in the English alphabet?
CORPORATION
A. 4 B. 1
C. 2 D. 3

Directions (108 – 110): are based on the following information.
Kalpana is standing 6 mtr south of Alka. Cinthia is standing 12 mts East of Kalpana. Sameera is standing 10 mtr South of Cinthia. Sameera is also 12 mts East of Ella and Jasmine is 8 mts North of Ella.

108. In a class thirty three students, Mohan's rank is 12th from the top, but his twin brother Mohit is 4 rank above from him. What is Mohit's rank from the bottom?
   A. 21 B. 29
   C. 26 D. 25
109. If Kalpana walked 4 mts towards her South, how far is she standing from Ella?
   A. 10 mts B. 4 mts
   C. 5 mts D. 6 mts
110. How far is Kalpana standing from Jasmine?
   A. 10 mts B. 1 mts
   C. 2 mts D. 8 mts
111. Micro-teaching is :
   A. teaching micro-concepts of the subject
   B. teaching at micro level
   C. providing detailed explanation of concepts and principles
   D. practicing different teaching skills separately
112. Preparation of a test according to test specifications in the blue print mostly enhances :
   A. construst validity
   B. reliability
   C. content validity
   D. concurrent validity
113. The most common model a child selects to guide his life is :
   A. a person who approximates the child's self ideal
   B. an older sibling
   C. a parent, a teacher or a person in authority
   D. a person whose conduct approaches perfection
114. Which of the following is not true about teaching?
   A. Teaching is necessary but not a sufficient condition of education
   B. As a result of teaching the students must learn
   C. Teaching involves the intention that some one must learn something
   D. Teaching is characterized by a special relationship between the teacher and the taught
115. As to the question of values :
   A. The pragmatist and the realist reject supernaturalism as a satisfactory source of values
   B. The realist and idealist both obtain their values from man's experiences
   C. The pragmatist and the idealist derive their values from sources out side of man
   D. The idealist and realist both obtain their values from intuition and reason
116. In which type of thinking does a person begin with multiple ideas and reaches "one" solution?
   A. Convergent thinking
   B. Vertical thinking
   C. Brain storming
   D. Divergent thinking
117. Social development is essentially a matter of :
   A. The development of social skills.
   B. Conformity to the demands of the social order.
   C. Achievement of social security and acceptance.
   D. The integration of one's purposes with those of the social order.
118. A type of grading that asserts fixed proportion of learners at different grade points is known as :
   A. Absolute grading
   B. Direct grading
   C. Indirect grading
   D. Relative grading
119. What does the abbreviation ADHD stand for?
   A. Attention Deficit Hyper Ventilating Disorder
   B. Attentive Design Hand Disorder
   C. Attention Deficit Hyperactivity Disorder
   D. All DIET Hyperactivity Disorder
120. Which of the following best describes the extent of the effect of heredity upon development?
   A. Heredity determines how far we will go
   B. Heredity is the primary determinant of how far we can go
   C. Heredity is the primary determinant of how far we will go
   D. Heredity determines how far we can go

121. The field Theory of Learning places primary emphasis upon :
   A. the role, the attainment of one's goals, plays, in what is learned
   B. the wholeness of learning process
   C. the wholeness of learning situation
   D. the purposiveness of behaviour
122. Which of the following is an example of a Specific Learning Disability?
   A. Autistic Spectrum Disorders
   B. Mental retardation
   C. Dyslexia
   D. ADHD
123. Arrange the following stages of counseling in which these are followed?
   Codes :
   (a) Establishing empathic understanding
   (b) Termination and follow up
   (c) Initial procedures
   (d) intervention strategies
   Codes :
   A. (a), (d), (b), (c)
   B. (d), (c), (b), (a)
   C. (a), (c), (d), (b)
   D. (a), (b), (d), (c)
124. It is a pragmatic position that :
   A. The purpose of play is to improve the ability to work
   B. No institution is too sacred to escape critical analysis
   C. The opposite of an evil is good
   D. What is good for the individual is inherently good
125. The basic purpose of supervision is to :
   A. help children learn more effectively
   B. help teachers improve their techniques of teaching
   C. help teachers improve their understanding of children
   D. help teachers become skilled in dealing with children
126. Those whose educational philosophy is rooted in pragmatism :
   A. consider that I.Q. is innate and constant
   B. reject the scientific method of experimentation
   C. maintain that complete objectivity is possible
   D. claim that knowledge is tentative; truth is relative
127. Integrated education for the disabled implies :
   A. part schooling in special school and then part in normal schools
   B. admitting disabled children in special school pertaining to their abilities
   C. providing them education along with normal children from the beginning
   D. only special teachers to teach such children
128. Joyce and Weil (1980) classified different teaching models into four distinct family. Which of the following does not belong to the group?
   A. Behaviour modification family
   B. Information processing family
   C. Personal family
   D. Eclectic learning family
129. The basic ideal of a democratic society is :
   A. frequent criticism of whatever one thinks as wrong
   B. powerful leadership
   C. belief in the opinions of the leader
   D. respect for the enlightened individual
130. Cumulative frequency graph is known as :
   A. Bar diagram B. Ogive
   C. Pie-diagram D. Histogram
131. The most important advantage of the true-false test is _____.
   A. the high diagnostic value
   B. its elimination of guessing through correction
   C. its wide sampling
   D. the validity of its items
132. Which one of the following is often true about mental retardation?
   A. Almost all types of physical injuries and trauma may cause mental retardation
   B. The parents of mentally retarded children are usually mentally retarded
   C. Chronic infection and diseases of the mother may cause mental retardation in the child
   D. The children of extremely poor families are bound to be mentally retarded
133. Which of the following cannot be achieved by using objective type test items?
   A. High degree of reliability
   B. Objectivity in scoring
   C. Wide content coverage
   D. Problem solving abiltiy

134. The primary purpose served by A.V. aids is to :
   A. quiet down a class whenever it gets restless and noisy
   B. clarify certain aspects of the learning experience
   C. provide variety from too exclusive a use of a verbal approach
   D. permit meaningful student participation in actual learning experiences
135. Three of the following are essential for teachers to do if schools are to fulfill the expectations of the society. Which one is not?
   A. They must relate school activities to cultural patterns
   B. They must record and guide behaviour in social interaction
   C. They must make the school a replica of adult society
   D. They must know the cultural heritage of students
136. In which of the following methods the existing knowledge is used to draw conclusions?
   A. Positivistic method
   B. Inductive reasoning method
   C. Deductive reasoning method
   D. Survey method
137. For learning to be effective, a goal must be meaningful in terms of :
   A. The standard of the school.
   B. The curricular objectives.
   C. The intellectual ideas involved.
   D. The learner's needs and purposes.
138. Which of the following is not correct about the NCERT?
   A. Its main concern is to improve the quality of school education
   B. It is a statutory body created by the Act of Parliament
   C. A registered society under Registration of Societies Act
   D. An autonomous organization under the Govt. of India
139. The curriculum of the school exists for the purpose of :
   A. providing the child with organized meaningful educative experiences
   B. setting standards of academic attainments
   C. providing uniformity in Indian education
   D. providing the child with skills necessary for effective and meaningful living
140. Which of the following statements concerning the validity and reliability of a test is most accurate?
   A. A test cannot be reliable unless it is standardized
   B. A test cannot be valid unless it is reliable
   C. A test cannot be valid unless it is objective
   D. A test cannot be reliable unless it is valid
141. Which one of the following is the proper order of the Maslow's Hierarchy of human needs?
   A. physiological, safety, love/ belongingness, self-esteem, self-actualization.
   B. physiological, love or belongingness, safety, self esteem, self-actualization.
   C. love/belongingness, physiological, self-esteem, safety, self-actualization.
   D. self-esteem, physiological, love/ belongingness, safety, self-actualization.
142. What is the basic reason for studying the individual pupil?
   A. To keep update in respect of educational theory and practice.
   B. To place him homogeneouosly, hence facilitate educational administration.
   C. To help develop the potentialities and identify his weaknesses.
   D. To find out what one has learned, hence start instruction at that point.
143. Research studies reveal that indoctrinating children in religious creeds and ideology :
   A. resulted in a significant decrease in socially approved behaviour
   B. made no significant increase in socially approved behaviour
   C. resulted in 60% increase in socially approved behaviour
   D. produced a drastic reduction in crimes
144. The most important function of the teacher is to :
   A. maintain order and discipline in the class
   B. guide pupils growth
   C. provide remedial help wherever needed
   D. provide effective teaching

145. The chief "selling point' of the essay examination is its :
   A. Ability to measure skill in summarizing and organizing
   B. High validity
   C. High diagnostic value
   D. High reliability
146. Creative children can not be identified through :
   A. battery of I.Q. tests
   B. certain observational techniques
   C. aptitude tests
   D. interview
147. To educate according to nature means :
   A. to set up educational institutions in the lap of nature like the Ashrams in good old days
   B. to educate according to "natural laws" of human development
   C. to study natural laws and apply them to the educational process
   D. to return to the natural as opposed to the artificial in life
148. When school children become mischievous, explosive, rebellious, or apathetic, the teacher should first look into :
   A. the undermining influence of home and community
   B. the atmosphere of the home which the child comes from
   C. the appropriateness of the work assigned and the demands made on them
   D. the sociometric structure of the class
149. Objectives of education are not helpful in :
   A. preparing evaluation tools
   B. understanding child development
   C. selecting instructional material
   D. designing learning experiences
150. The lecture method would be most appropriate when used to :
   A. teach controversial topics
   B. hold the attention of the unruly class
   C. develop interest and supplement the text
   D. ensure complete coverage of material